Comparing Money

Answer Key

Count the coins. Use >, <, or = to compare the money.

1)

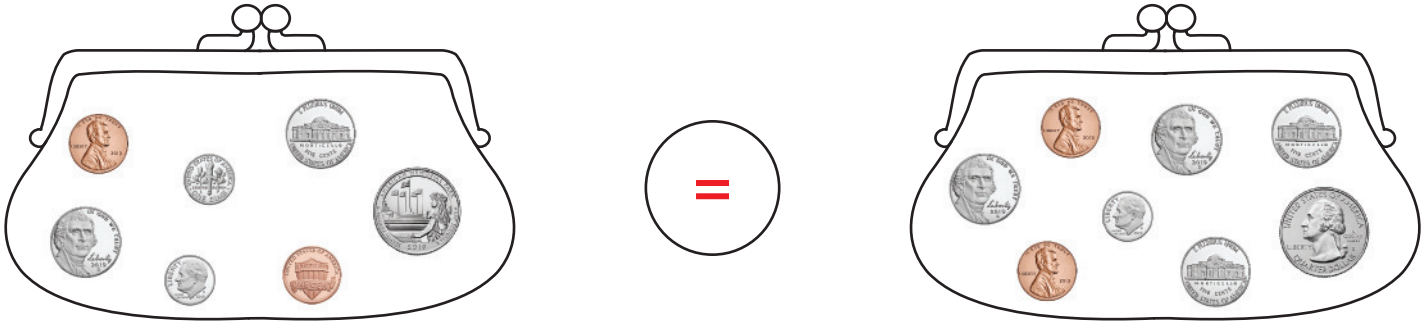

=

2)

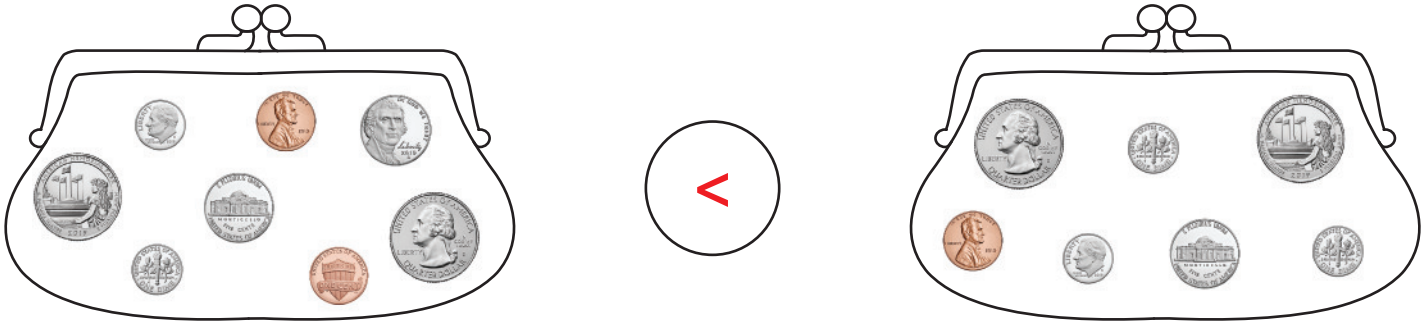

<

3)

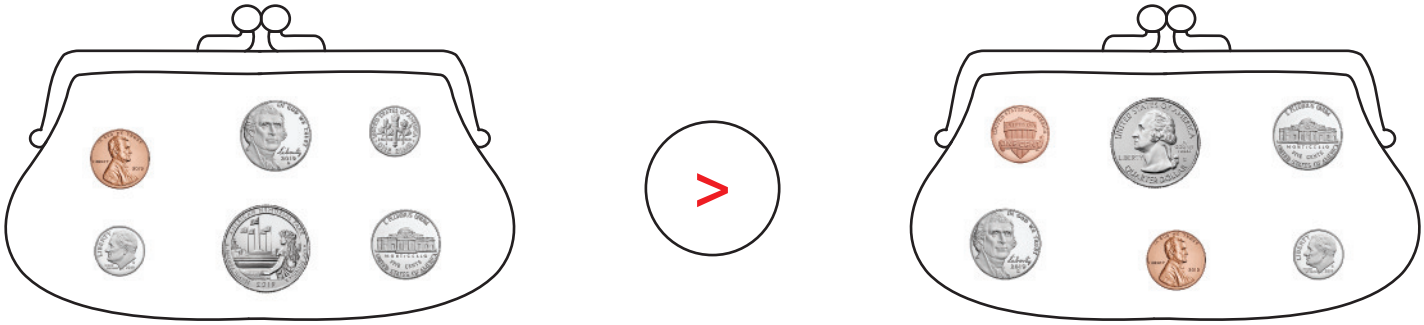

>

4)

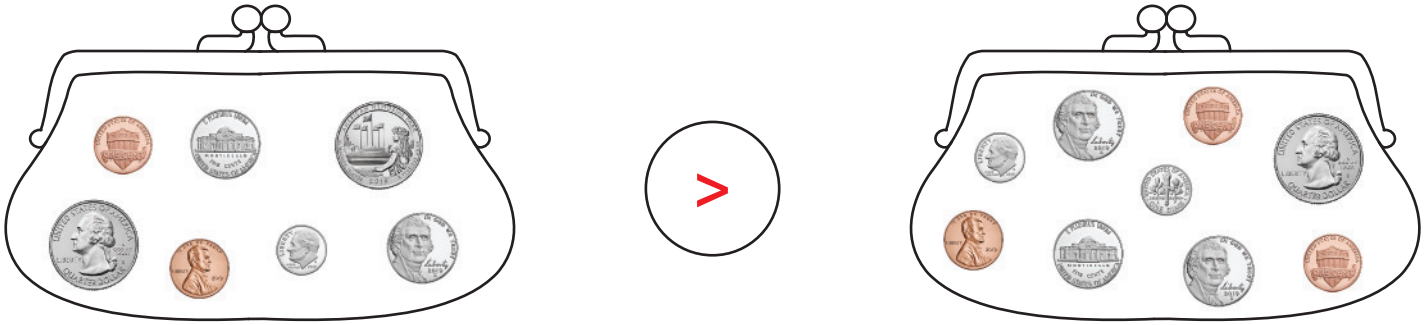

>

5)

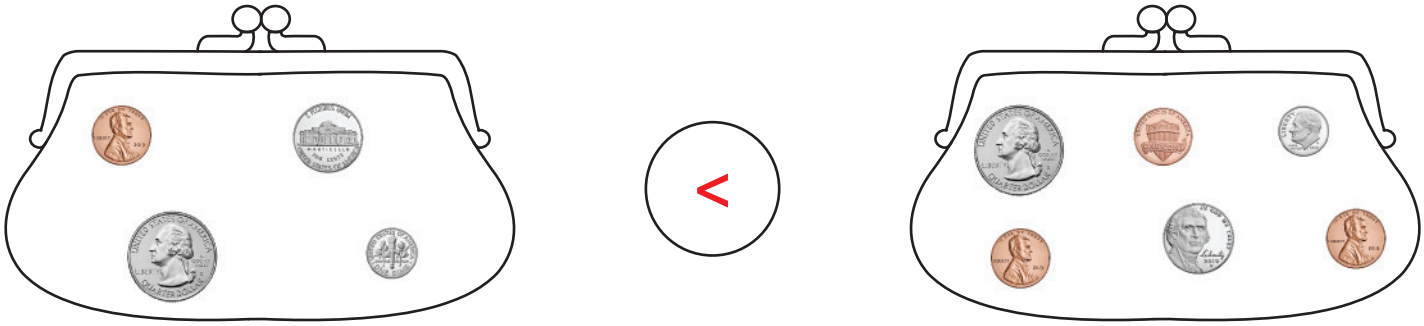

<