Comparing Money

Answer Key

Count the coins. Use >, <, or = to compare the money.

1) 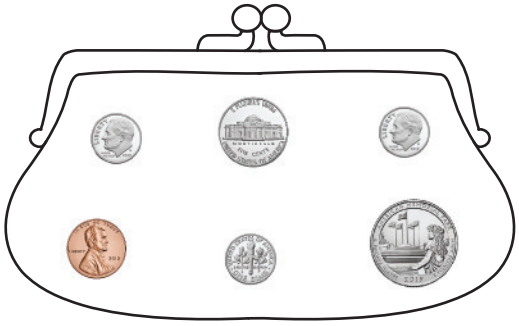 > 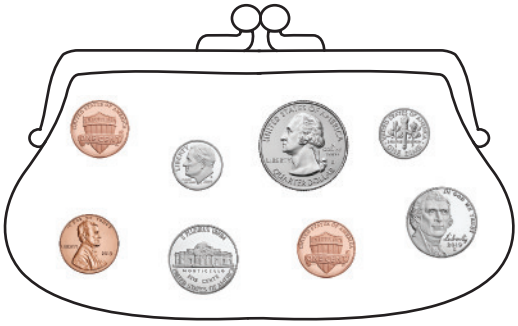

2) 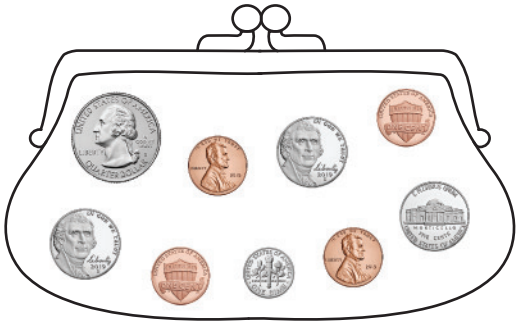 < 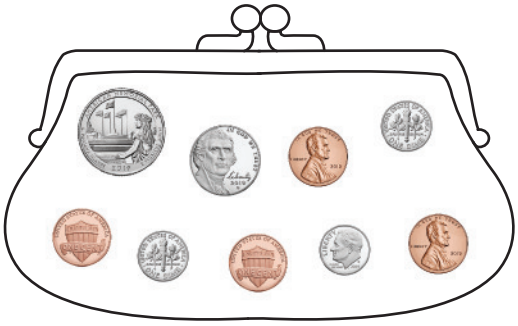

3) 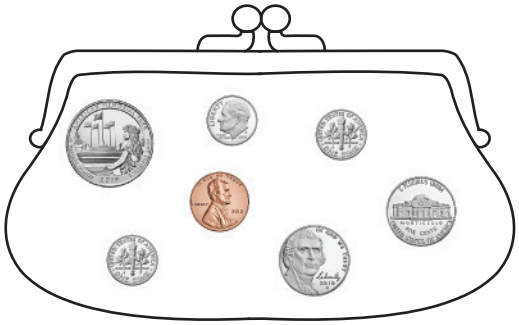 = 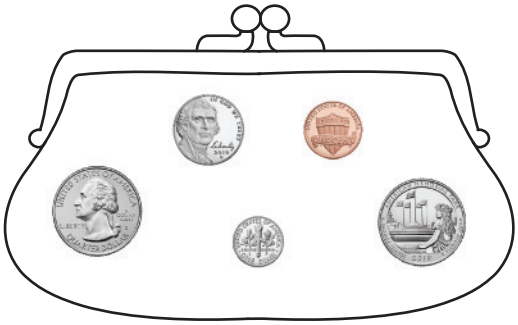

4) 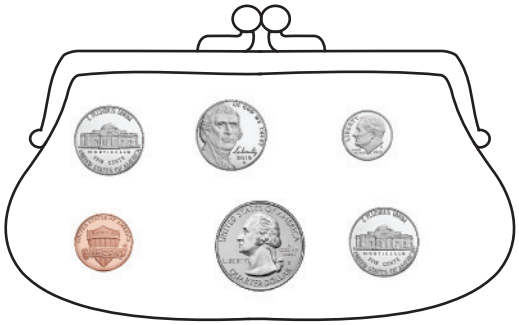 < 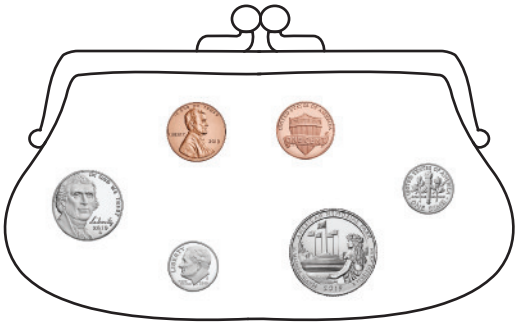

5) 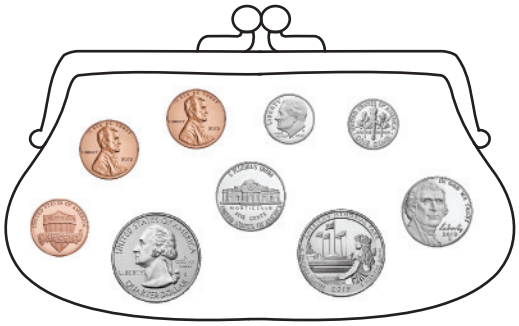 > 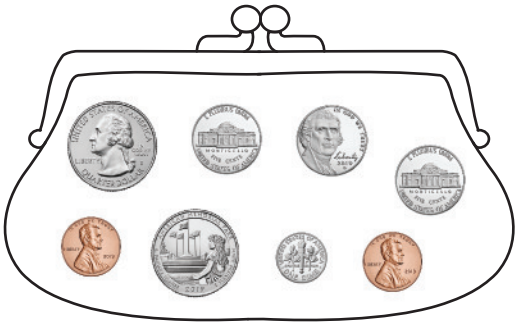