Measuring Length

Measure the length of each ribbon, assuming that the tape starts at 0 cm.

1) 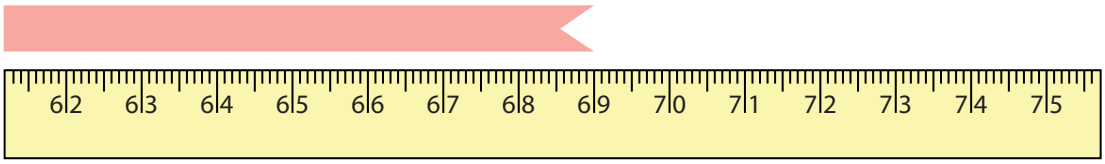

cm

2) 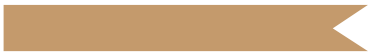

cm

3) 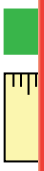

cm

4) 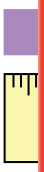

cm

5) 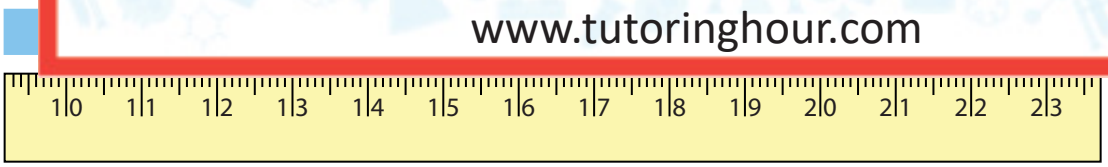

cm

Preview

Become a member to unlock unrestricted access to both printable and online worksheets.

www.tutoringhour.com

6)

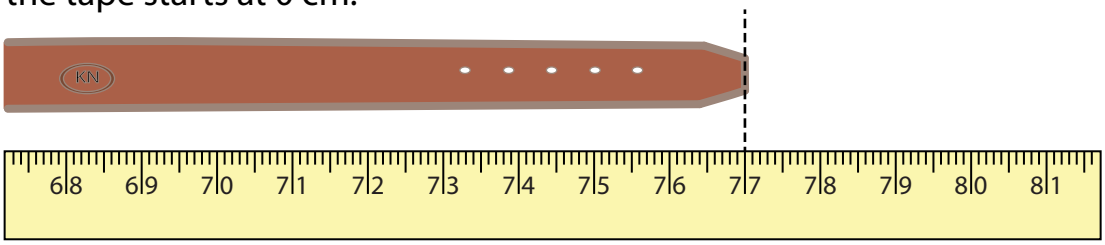

Mia buys a belt to cinch her dress at the waist. Measure the length of the belt, assuming that the tape starts at 0 cm.

_____