Measuring Length

Measure the length of each ribbon, assuming that the tape starts at 0 cm.

1) 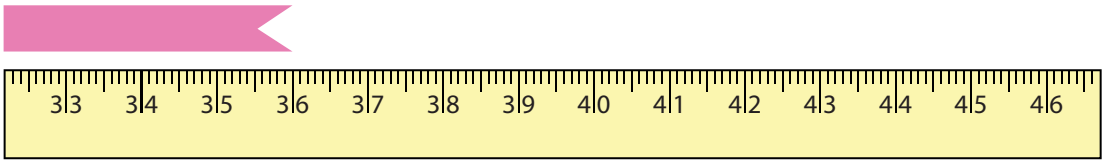

cm

2) 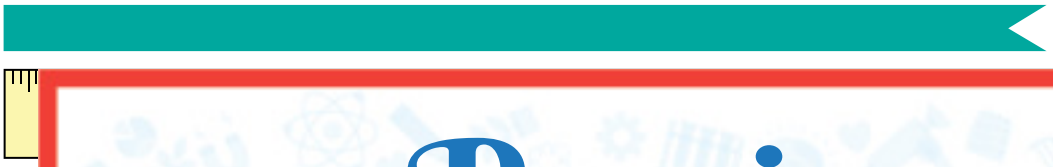

cm

3)

cm

4)

cm

5)

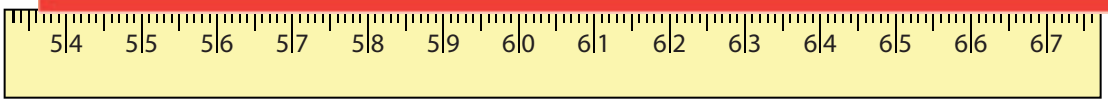

cm

Preview

Become a member to unlock unrestricted access to both printable and online worksheets.

www.tutoringhour.com

6)

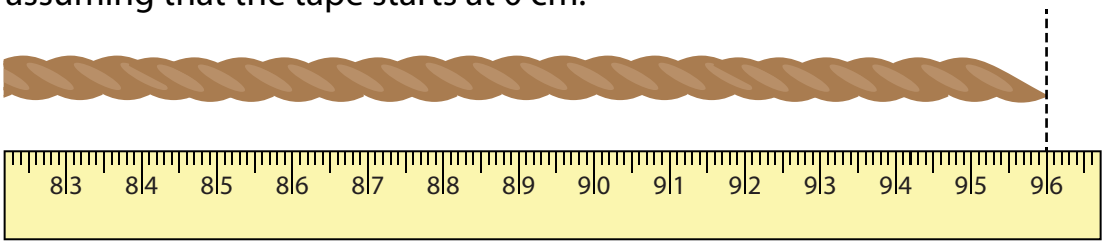

Lucas gets a rope to create a clothesline for drying laundry. Measure the length of the rope, assuming that the tape starts at 0 cm.