Measuring Objects Using a Ruler | Inches

Measure each object using the ruler.

1)

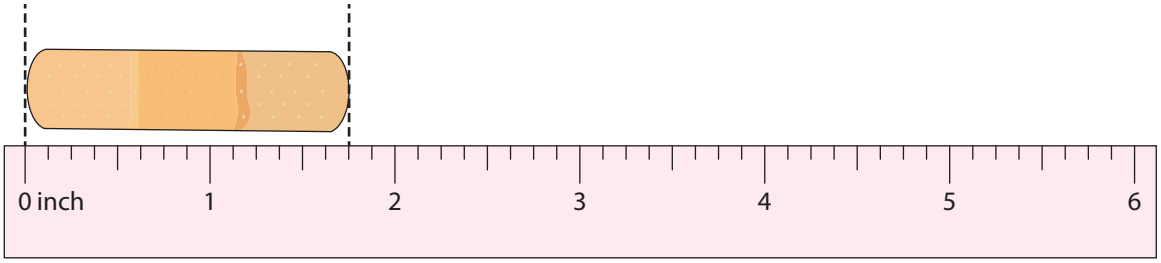

_____ inches

2)

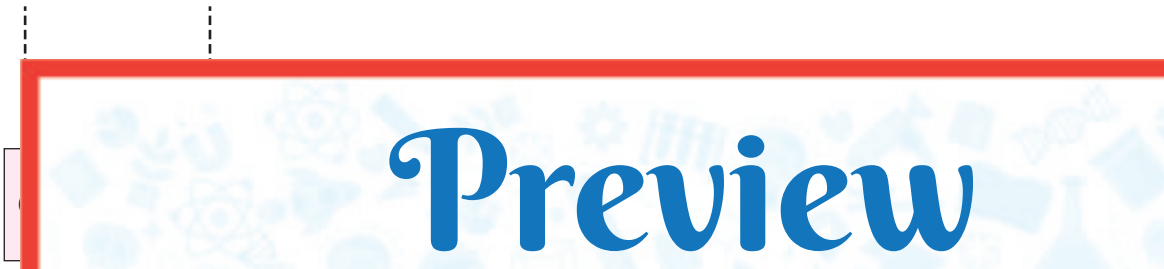

nches

3)

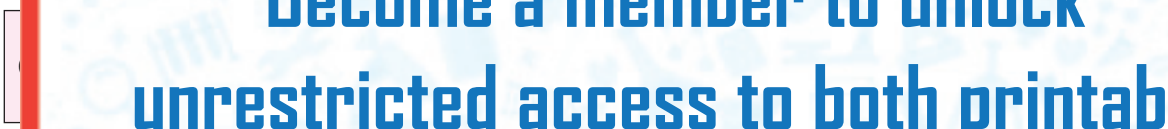

nches

4)

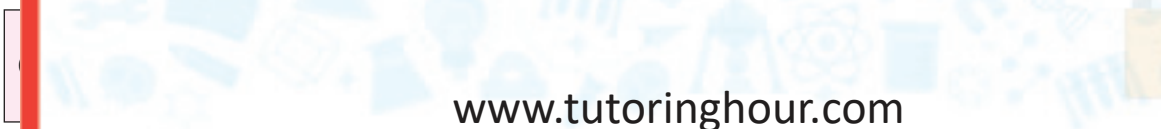

nches

Preview

Become a member to unlock unrestricted access to both printable and online worksheets.

www.tutoringhour.com

5)

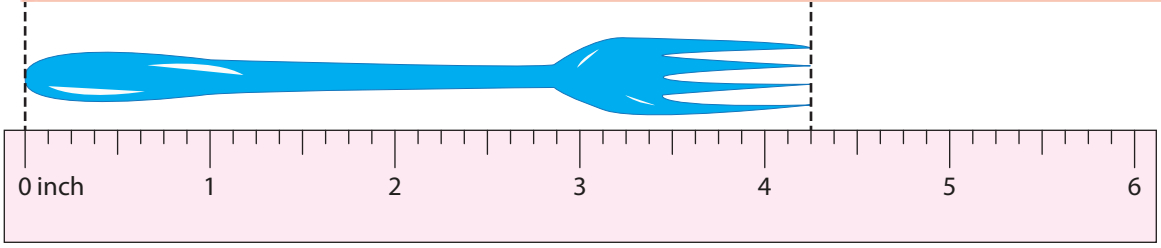

_____ inches

6)

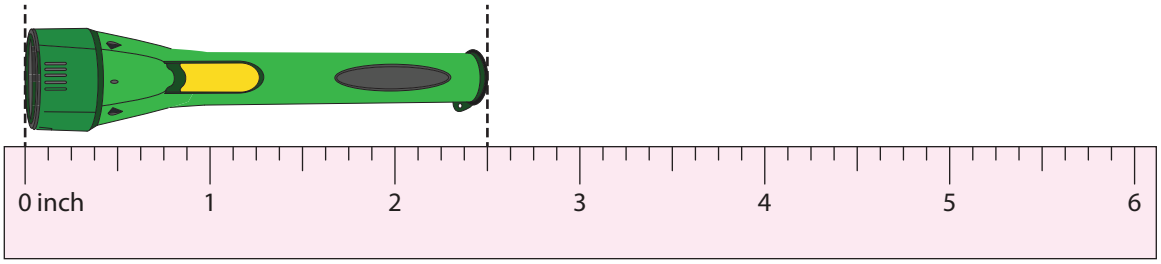

_____ inches