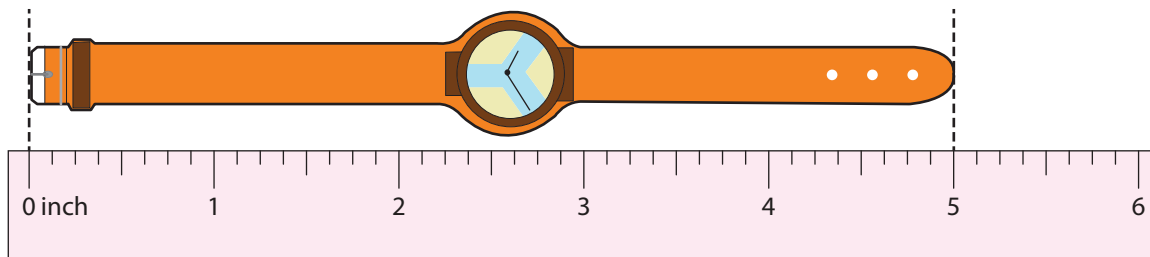


Measuring Objects Using a Ruler | Inches

Measure each object using the ruler.

1)




_____ inches

2)

Preview

Become a member to unlock
unrestricted access to both printable
and online worksheets.

www.tutoringhour.com




_____ inches

3)

Preview

Become a member to unlock
unrestricted access to both printable
and online worksheets.

www.tutoringhour.com



_____ inches

4)

Preview

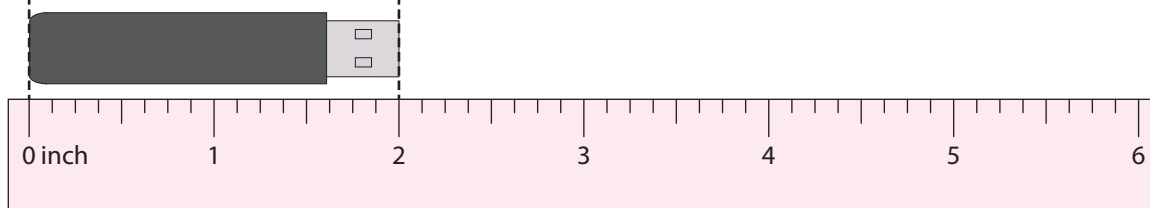
Become a member to unlock
unrestricted access to both printable
and online worksheets.

www.tutoringhour.com



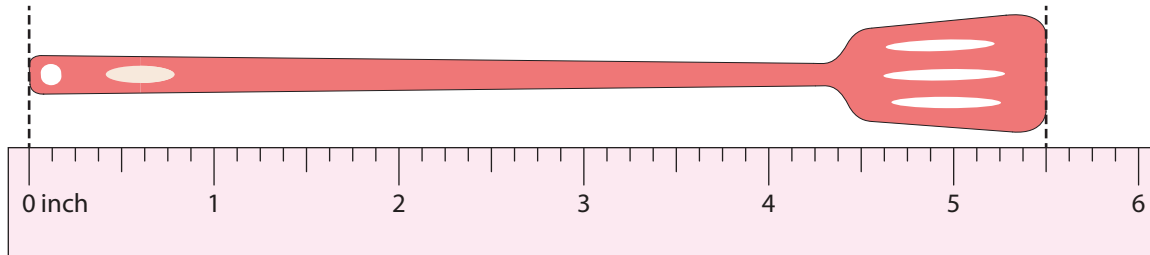
_____ inches

5)



_____ inches

6)



_____ inches