Reading a Ruler | Inches

Write the reading indicated by the pointer on each ruler.

1)

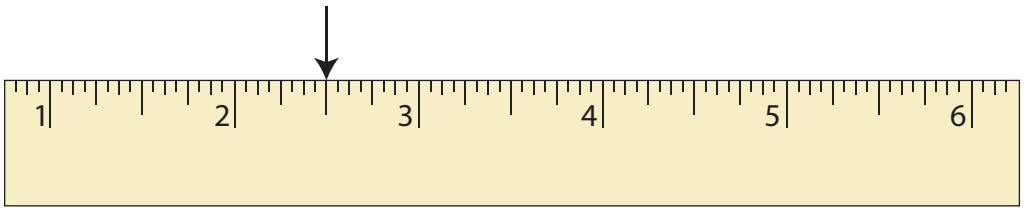

_____ inches

2)

es

3)

es

4)

es

Preview

Become a member to unlock unrestricted access to both printable and online worksheets.

www.tutoringhour.com

5)

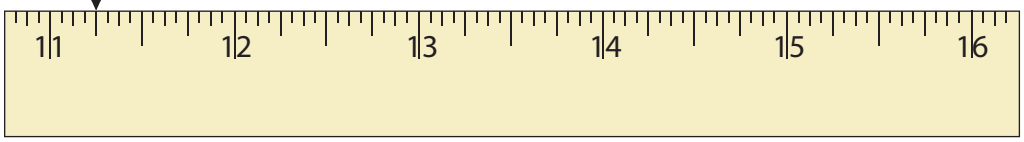

_____ inches

6)

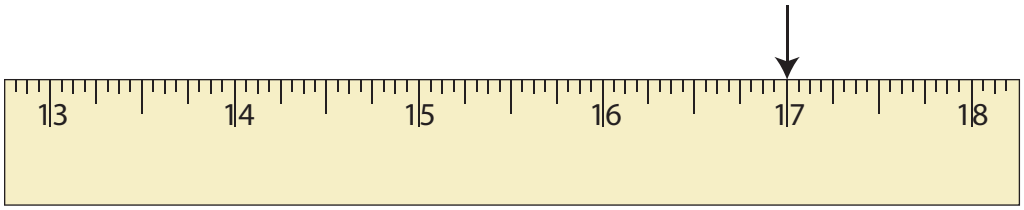

_____ inches