Reading a Ruler | cm

Write the reading indicated by the pointer on each ruler.

1)

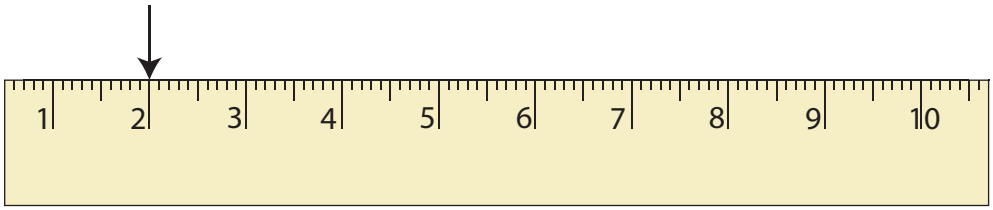

_____ cm

2)

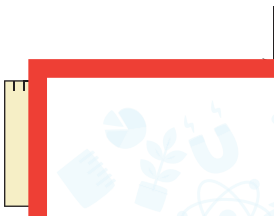

m

3)

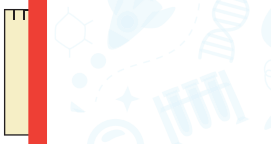

m

4)

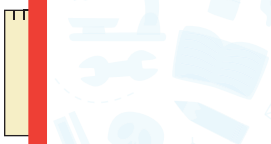

m

Preview

Become a member to unlock unrestricted access to both printable and online worksheets.

www.tutoringhour.com

5)

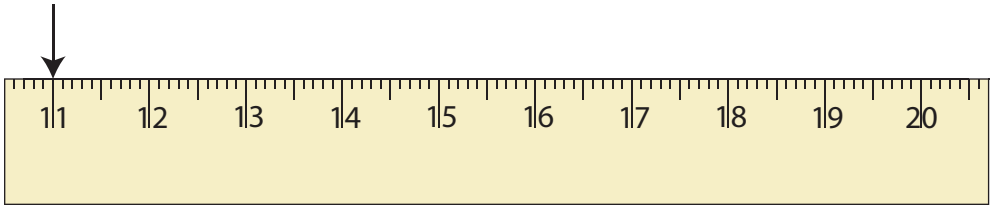

_____ cm

6)

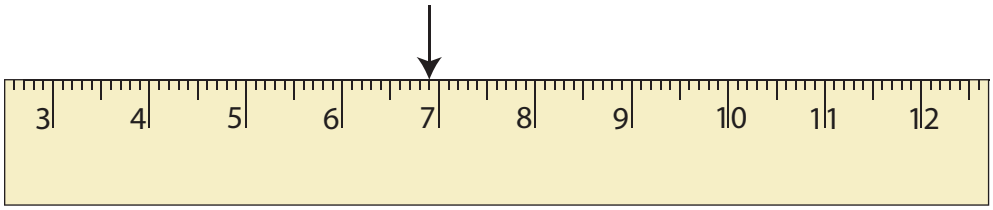

_____ cm