Measuring Objects Using Paper Clips

Answer Key

Measure each object using paper clips.

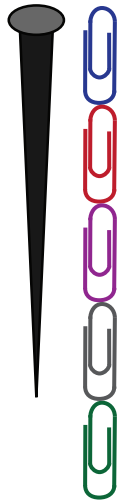

4 paper clips

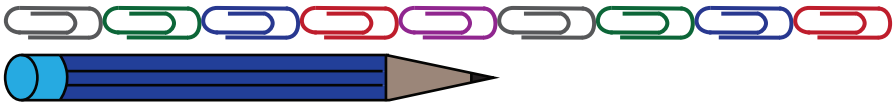

5 paper clips

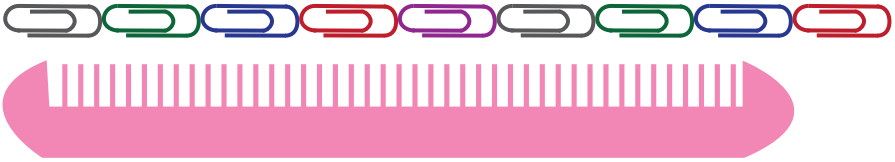

8 paper clips

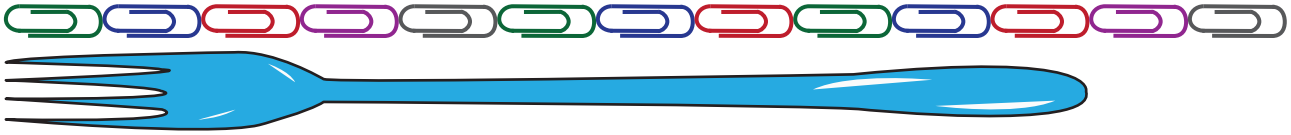

11 paper clips

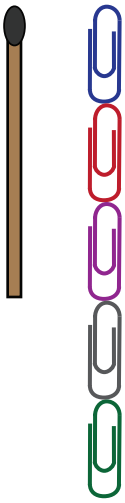

3 paper clips

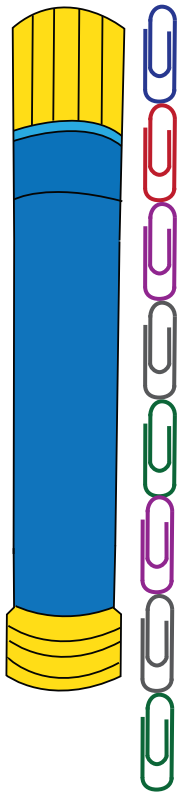

7 paper clips