Measuring Length

A) Measure the length of each line segment.

1) 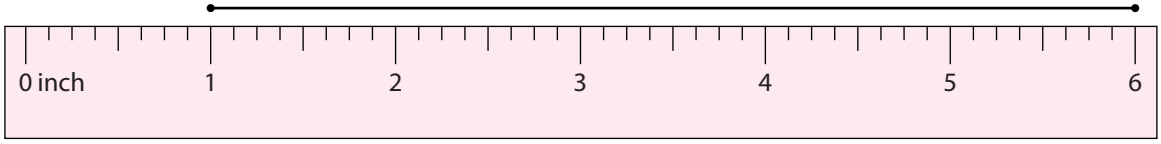

_____ inches

2) 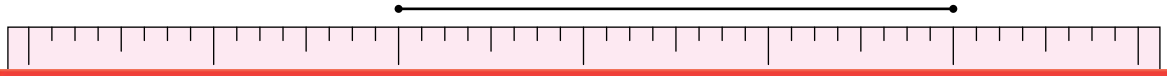
ches

3)
ches

4)
ches

Preview

Become a member to unlock unrestricted access to both printable and online worksheets.

www.tutoringhour.com

B) D

1) 2 inches

2) 5 inches

3) 4 inches