Measuring Length

A) Measure the length of each line segment.

1) 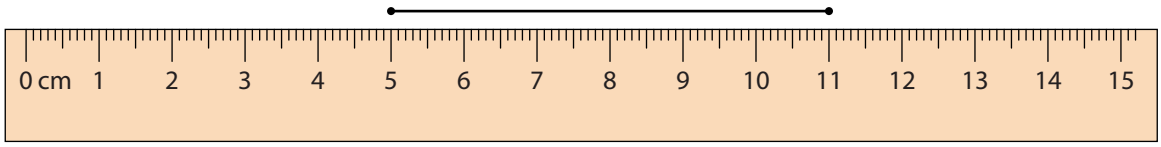

_____cm

2) 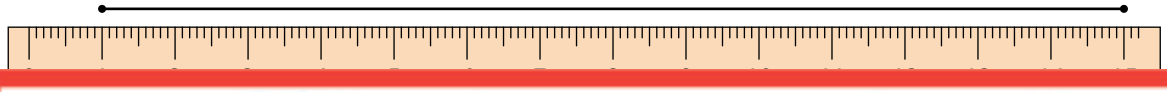
_____cm

3) _____cm

4) _____cm

Preview

Become a member to unlock unrestricted access to both printable and online worksheets.

www.tutoringhour.com

B) D

1) 13 cm

2) 7 cm

3) 4 cm