Estimating Length

A) Determine which unit of the length is the most appropriate to measure each object.

1) 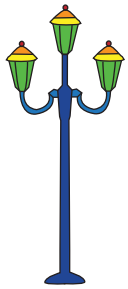

☐ cm

☐ m

2) 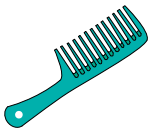

☐ cm

☐ m

3)

Preview

Become a member to unlock unrestricted access to both printable and online worksheets.

www.tutoringhour.com

B) S m.

k

pencil

C) Complete each sentence with an appropriate unit of measurement.

1) Noah makes a bow tie with a ribbon measuring 50 _____ (m/cm).

2) Oliver bought a rope measuring 8 _____ (m/cm) for a tug of war game.

3) Elijah cuts a piece of twine measuring 15 _____ (m/cm) to wrap around a tomato plant.