Estimating Length

A) Determine which unit of the length is the most appropriate to measure each object.

1) 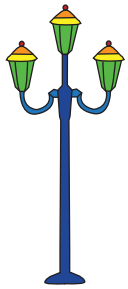

☐ inches

☐ feet

2) 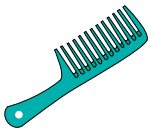

☐ inches

☐ feet

3)

Preview

Become a member to unlock unrestricted access to both printable and online worksheets.

www.tutoringhour.com

B) S m.

pencil

C) Complete each sentence with an appropriate unit of measurement.

1) Noah makes a bow tie with a ribbon measuring 20 _____ (feet/inches).

2) Oliver bought a rope measuring 25 _____ (feet/inches) for a tug of war game.

3) Elijah cuts a piece of twine measuring 6 _____ (feet/inches) to wrap around a tomato plant.