







Comparing Integers

A) Circle the fish with the larger integer in each bowl.



B) Circle the fish with the smaller integer in each bowl.

