Subtracting Fractions Using Visual Models

A) Observe each fraction model and complete the subtraction equation.

1) 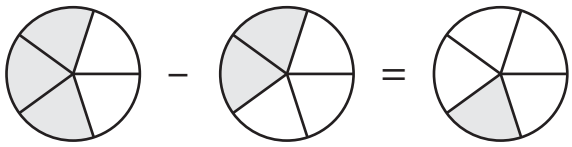

3 2

2) 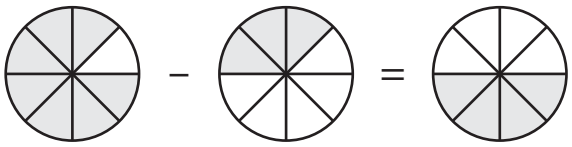

7 3

3)

5)

4 4

10 10

Preview

Become a member to unlock unrestricted access to both printable and online worksheets.

www.tutoringhour.com

B) Which of the following models represents a pair of fractions whose difference is $\frac{3}{8}$?

a) 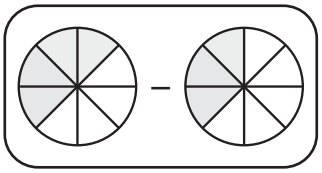

b) 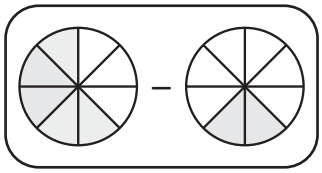

c) 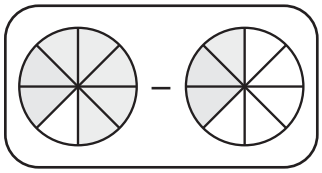