Subtracting Fractions Using Visual Models

A) Observe each fraction model and complete the subtraction equation.

1) 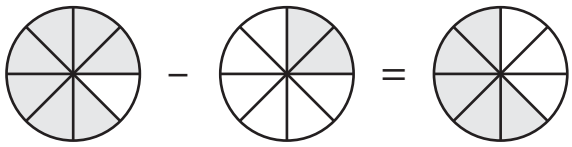

7 2 ☐

2) 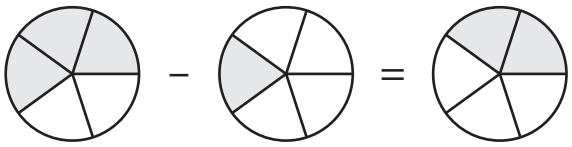

3 1 ☐

3) ☐

5) ☐

10 10 ☐

6 6 ☐

Preview

Become a member to unlock unrestricted access to both printable and online worksheets.

www.tutoringhour.com

B) Which of the following models represents a pair of fractions whose difference is $\frac{3}{16}$?

a) 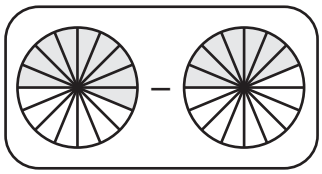

b) 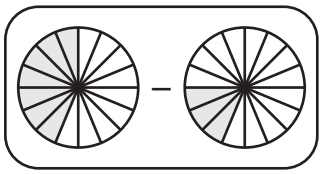

c) 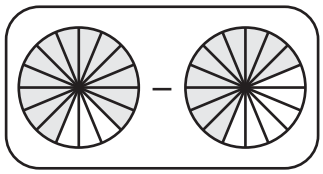