Fractions on a Number Line

A) Plot the given fraction on each number line.

1)

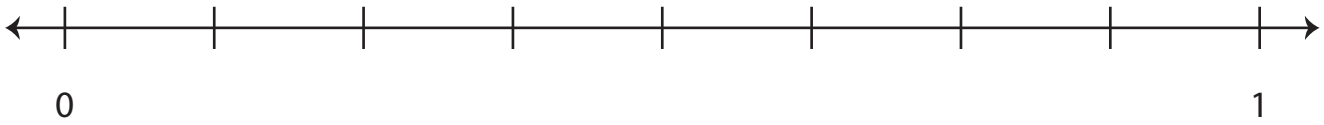

$\frac{5}{8}$

2)

3)

B) 1)

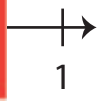

Preview

Become a member to unlock unrestricted access to both printable and online worksheets.

www.tutoringhour.com

2) Which number line represents the fraction $\frac{7}{10}$?

a)

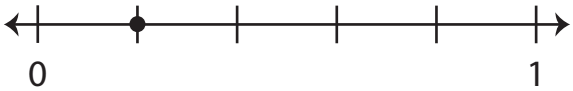

b)

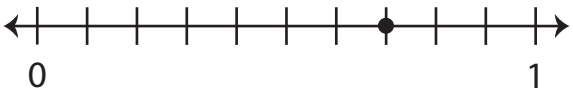

3) Which number line represents the fraction $\frac{2}{3}$?

a)

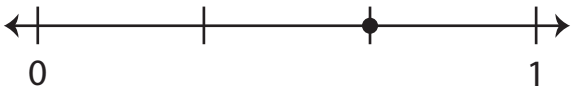

b)

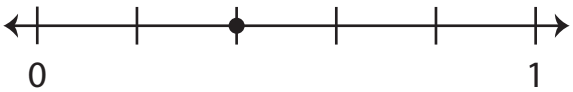