Fractions on a Number Line

A) 1) Identify the number line where the length of the highlighted segment is $\frac{1}{5}$.

a)

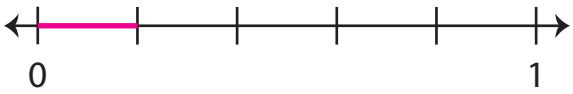

b)

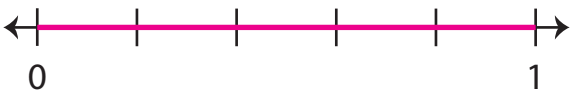

2) Identify the number line where the length of the highlighted segment is $\frac{1}{3}$.

a)

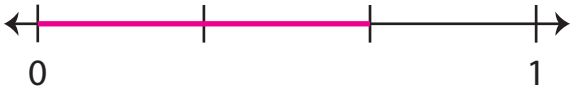

b)

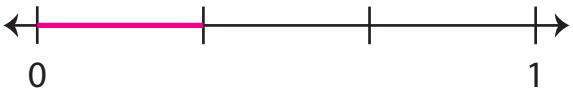

B) Which unit fraction is indicated by the dot on each number line?

1)

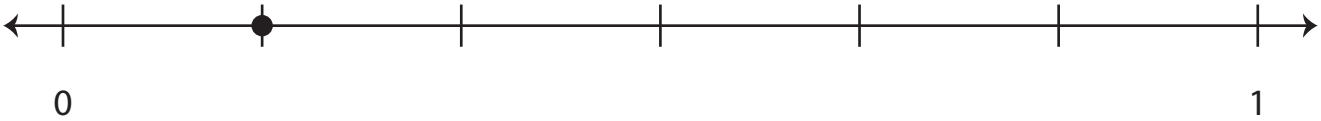

_____

2)

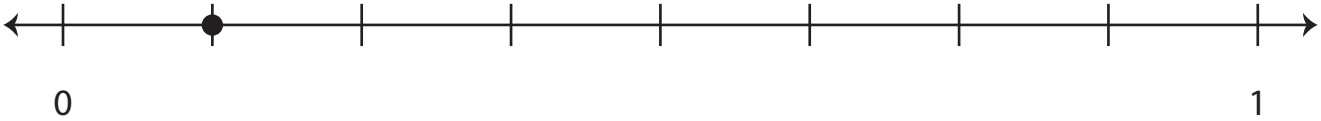

_____

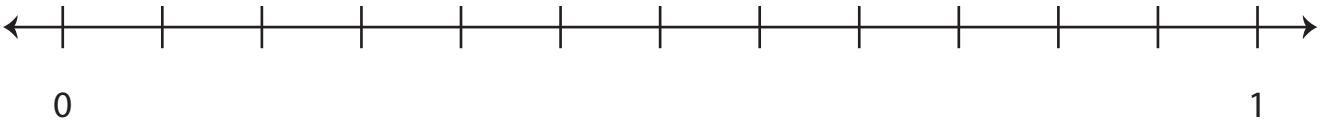

C) Plot $\frac{1}{12}$ on the number line.