Fractions on a Number Line

A) Fill in the missing fractions on each number line.

1) 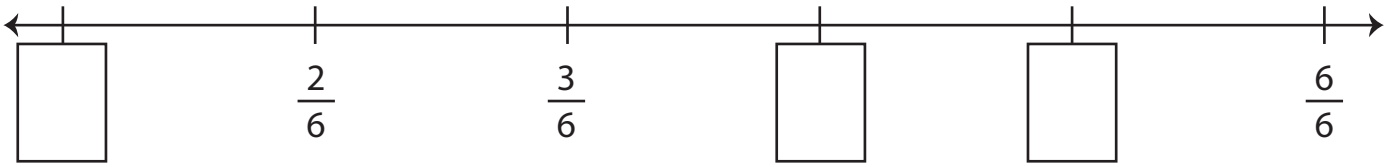

2) 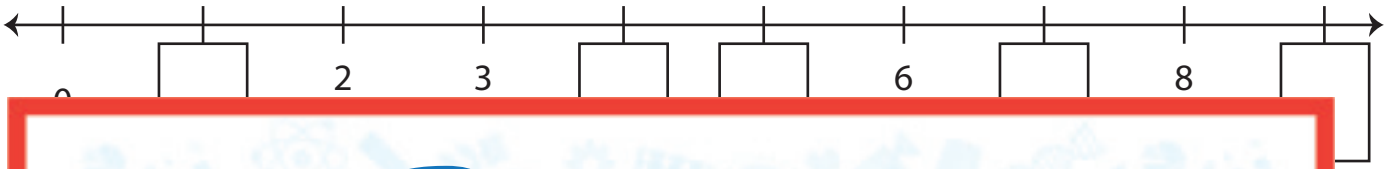

3)

B) W

1)

2) 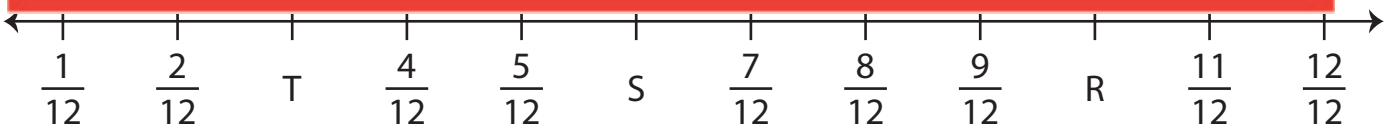

R = _____ ; S = _____ ; T = _____

3) 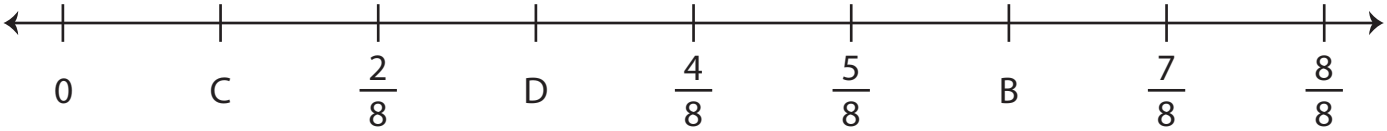

B = _____ ; C = _____ ; D = _____

Preview

Become a member to unlock unrestricted access to both printable and online worksheets.

www.tutoringhour.com