Multiplying Fractions | Area Model

Complete each multiplication equation using the area model.

1)

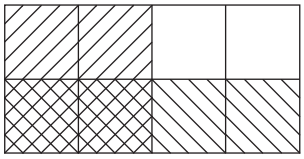

2)

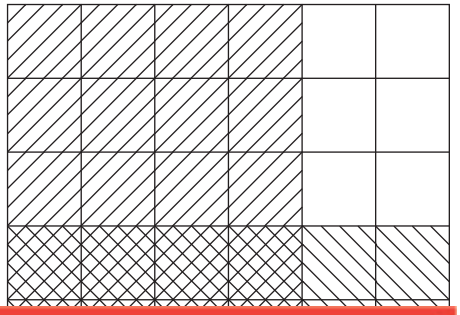

Preview

Become a member to unlock unrestricted access to both printable and online worksheets.

www.tutoringhour.com

3)

5)

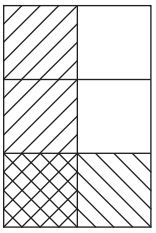

_____ × $\frac{1}{3}$ = $\frac{1}{6}$

6)

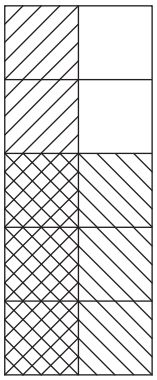

_____ × $\frac{3}{5}$ = $\frac{3}{10}$