Equivalent Fractions | Fraction Bars

Write the equivalent-fraction sentence for each pair of fraction bars.

1) 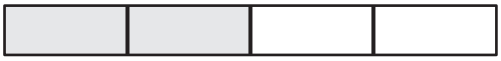 = 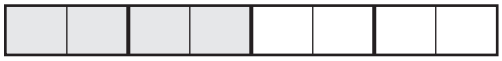

$\frac{\square}{\square} = \frac{\square}{\square}$

2)

3)

4)

Preview

Become a member to unlock unrestricted access to both printable and online worksheets.

www.tutoringhour.com

$\frac{\square}{\square} = \frac{\square}{\square}$

5) 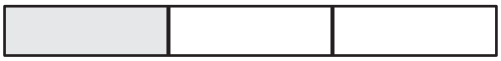 = 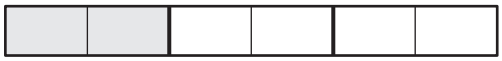

$\frac{\square}{\square} = \frac{\square}{\square}$