Comparing Fractions

Observe the fraction models, and compare the fractions using >, <, or =.

1)

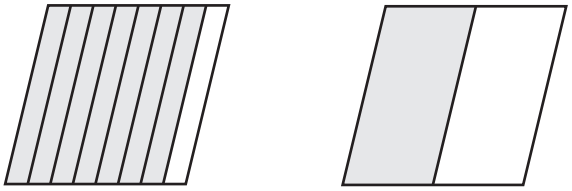

2)

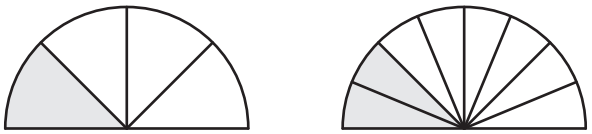

3)

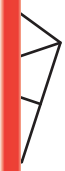

Preview

Become a member to unlock unrestricted access to both printable and online worksheets.

www.tutoringhour.com

5)

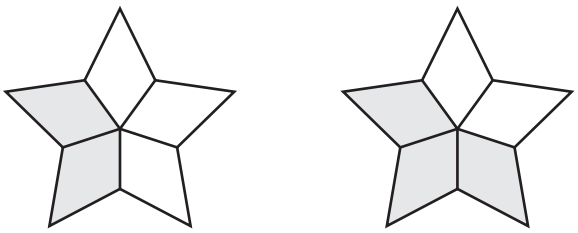

$\frac{2}{5}$ ◯ $\frac{3}{5}$

6)

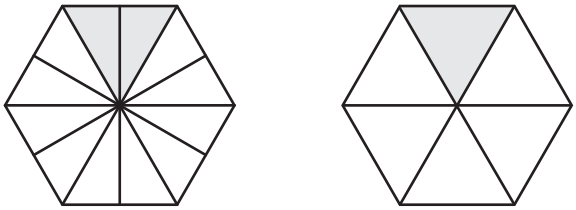

$\frac{2}{12}$ ◯ $\frac{1}{6}$