# Making a Whole

Observe each fraction model and complete the addition equation to make a whole.

1) 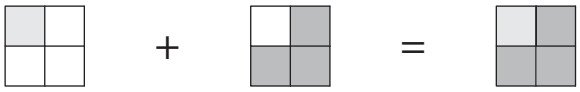

2) 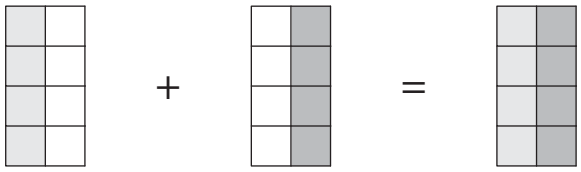

3) 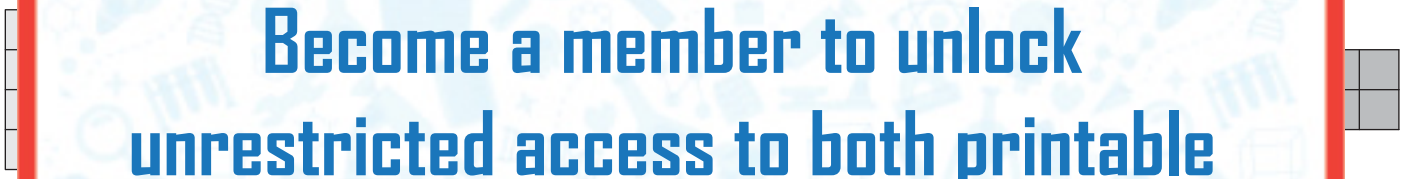

Preview

Become a member to unlock unrestricted access to both printable and online worksheets.

www.tutoringhour.com

5) 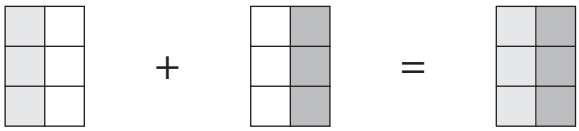

6) 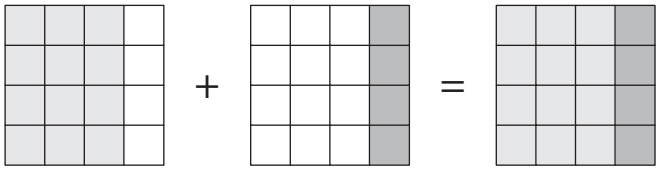

$\square + \frac{3}{6} = 1$

$\frac{12}{16} + \square = 1$