Equal Groups

Write a division equation to describe each model.

1)

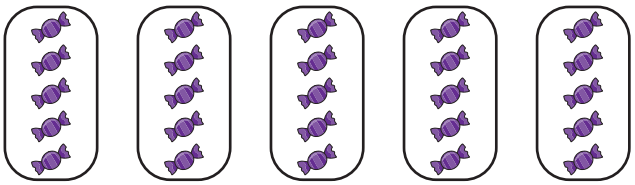

_____ ÷ _____ = _____ groups

2)

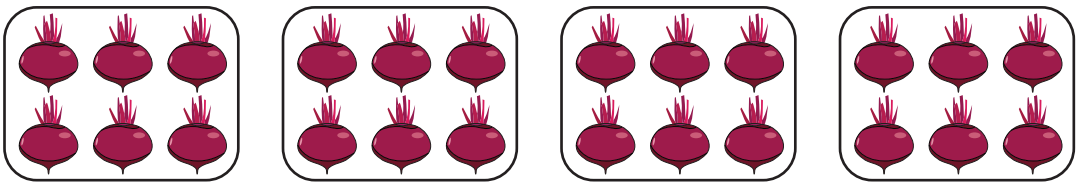

_____ ÷ _____ = _____ groups

3)

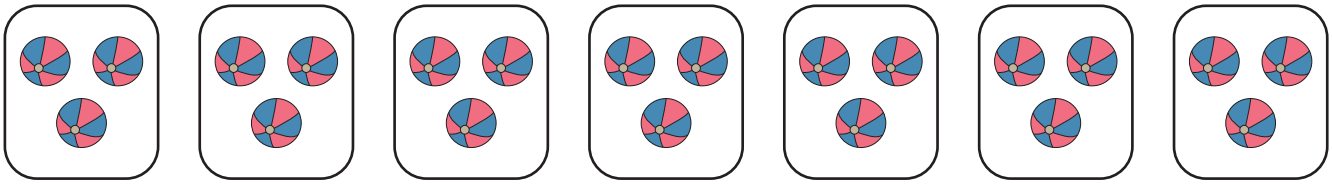

_____ ÷ _____ = _____ groups

4)

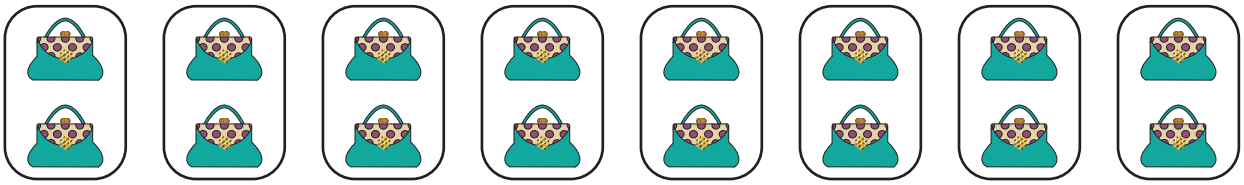

_____ ÷ _____ = _____ groups

5)

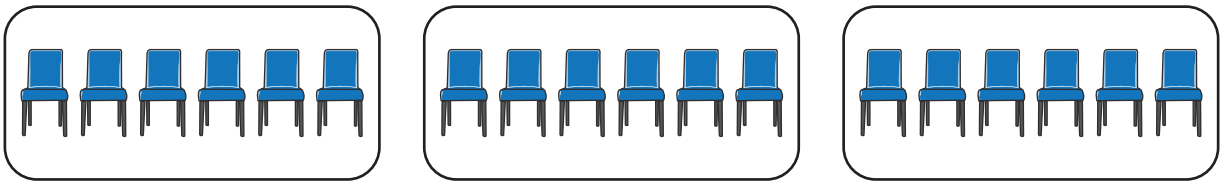

_____ ÷ _____ = _____ groups