Subtracting Decimals Using Number Lines

Write the subtraction sentence that describes each model.

1)

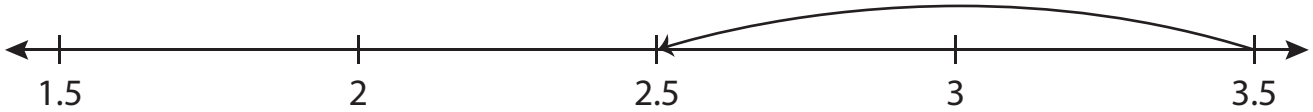

_____ – _____ = _____

2)

3)

4)

Preview

Become a member to unlock unrestricted access to both printable and online worksheets.

www.tutoringhour.com

5)

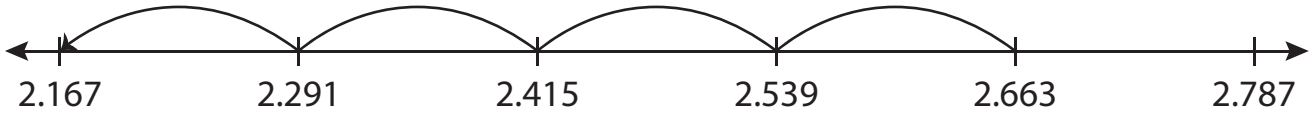

_____ – _____ = _____

6)

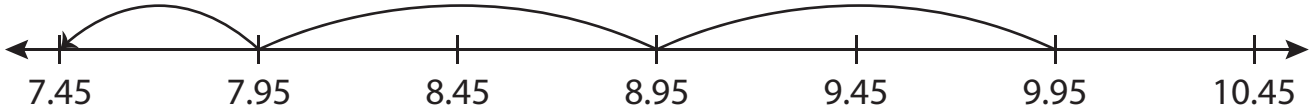

_____ – _____ = _____