Subtracting Decimals Using Number Lines

Find the difference using numberline.

1)

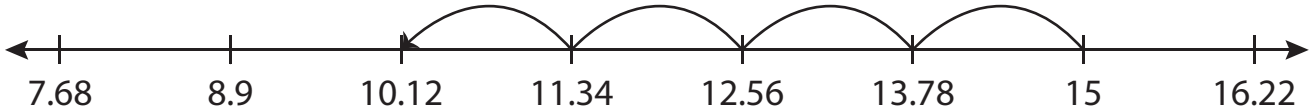

15 – 4.88 = _____

2)

3)

4)

Preview

Become a member to unlock unrestricted access to both printable and online worksheets.

www.tutoringhour.com

5)

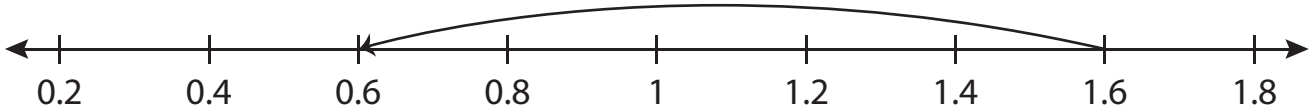

1.6 – 1 = _____

6)

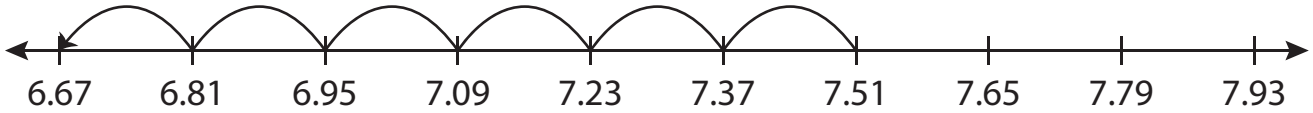

7.51 – 0.84 = _____