# Subtracting Decimals Using Blocks | Thousandths

| Ones | Tenths | Hundredths | Thousandths |
|---|---|---|---|
| 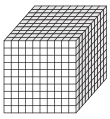 | 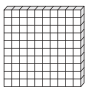 | 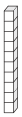 | 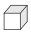 |

1) 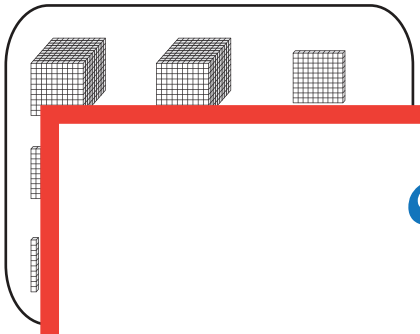 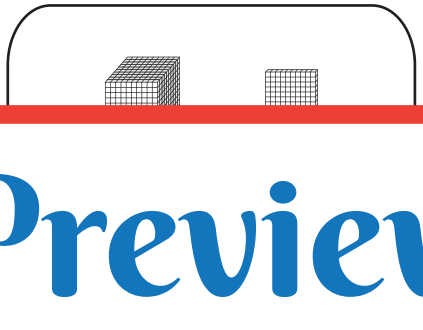 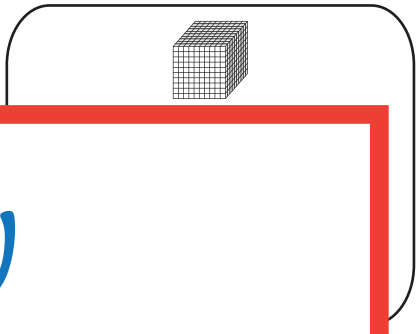

Preview

Become a member to unlock unrestricted access to both printable and online worksheets.

www.tutoringhour.com

2) 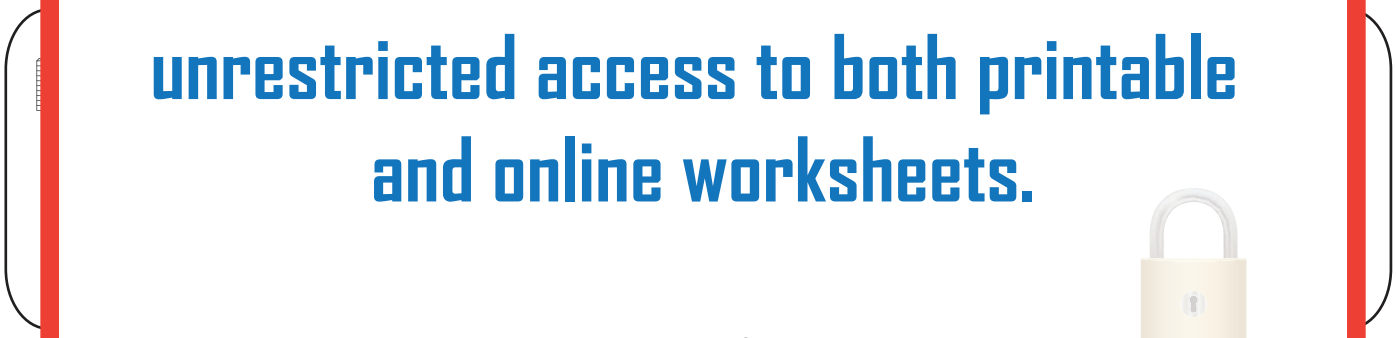

_____ – _____ = _____

3) 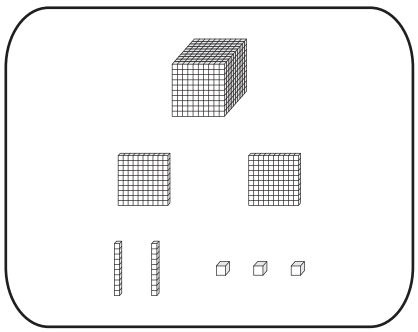 – 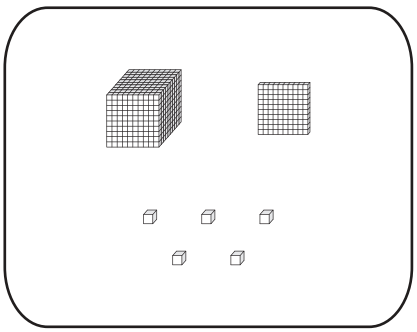 = 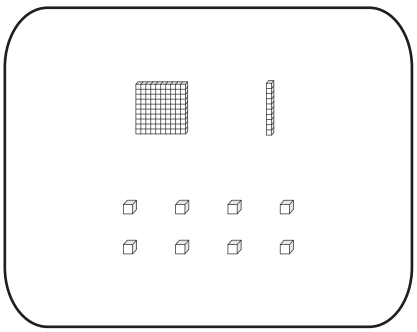

_____ – _____ = _____