Subtracting Decimals Using Blocks | Tenths

Tens	Ones	Tenths
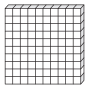	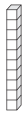	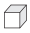

1) 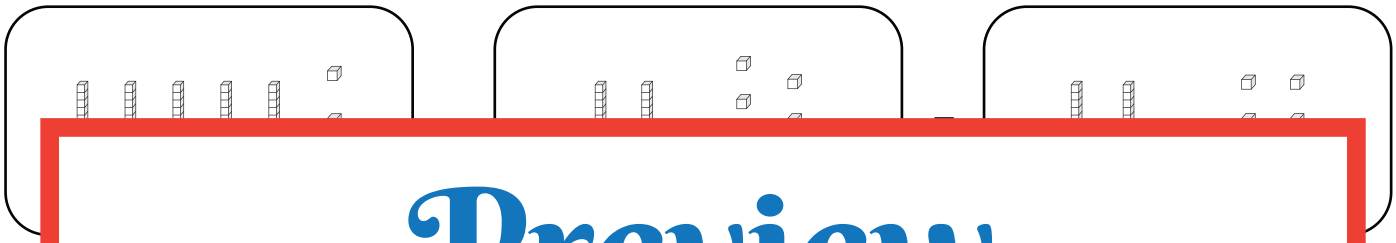

2) 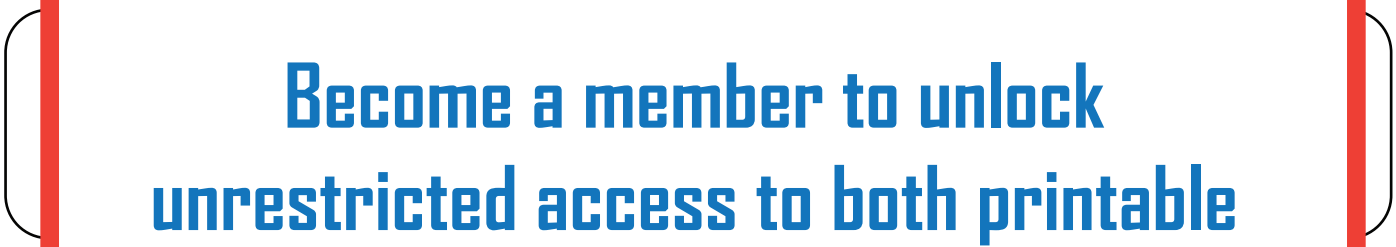

3) 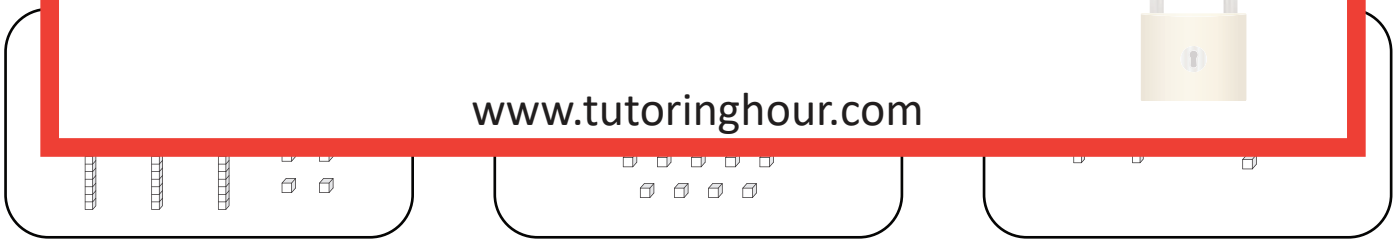

_____ – _____ = _____

4) 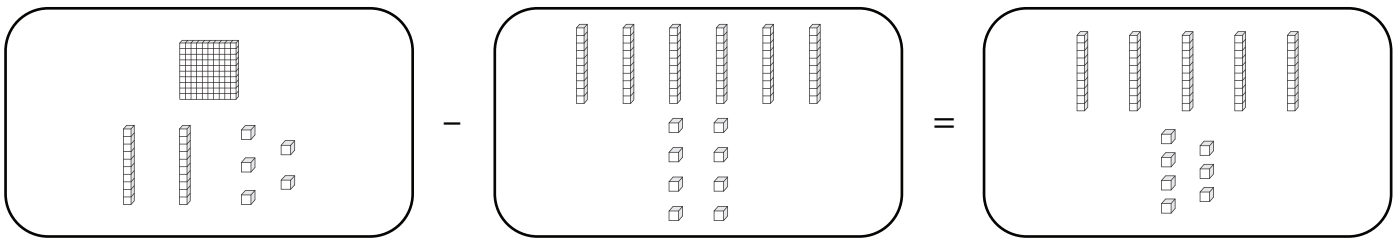

_____ – _____ = _____

Preview

Become a member to unlock unrestricted access to both printable and online worksheets.

www.tutoringhour.com