Subtracting Decimals Using Blocks | Hundredths

Tens	Ones	Tenths	Hundredths
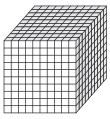	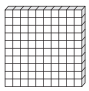	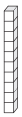	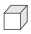

1)

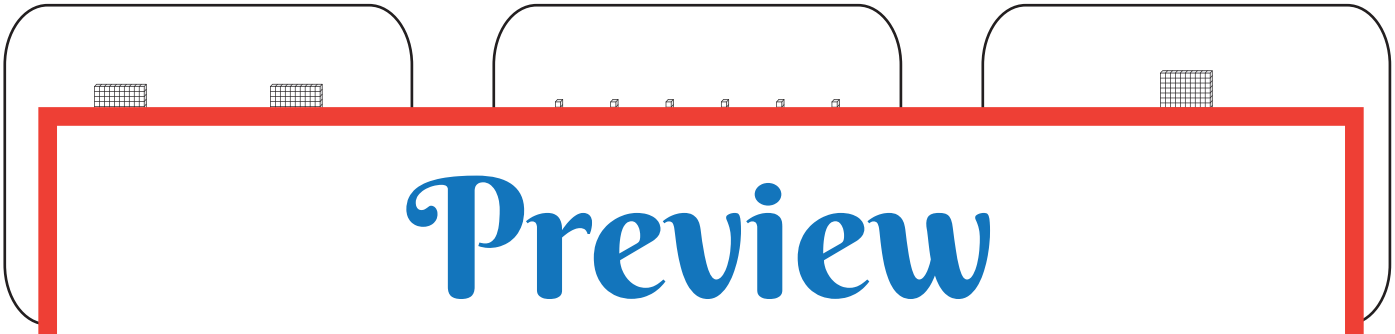

2)

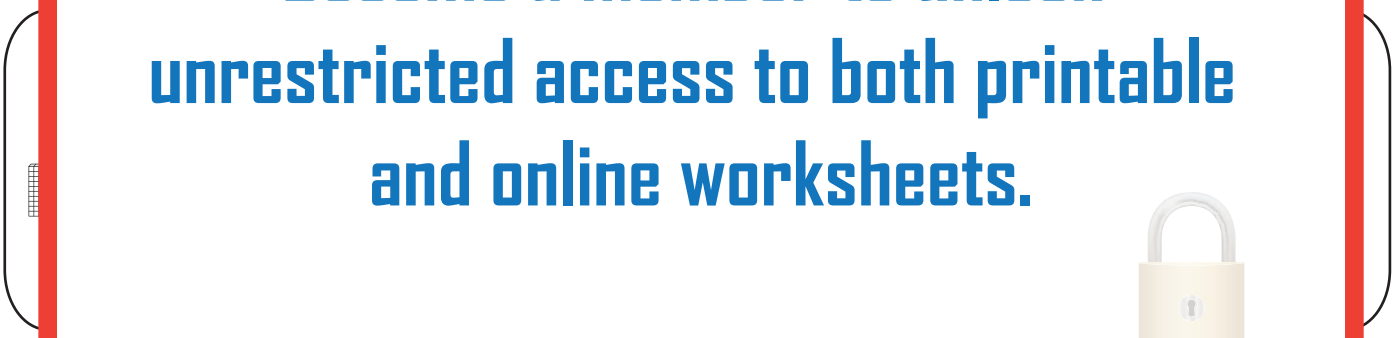

Preview

Become a member to unlock unrestricted access to both printable and online worksheets.

www.tutoringhour.com

_____ – _____ – _____

3)

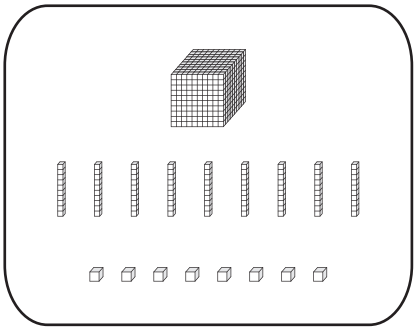

–

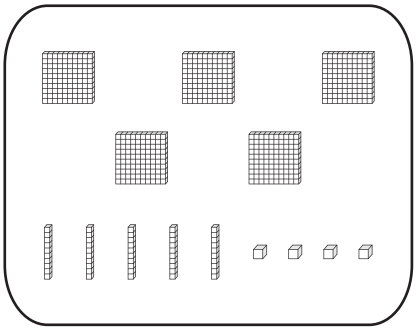

=

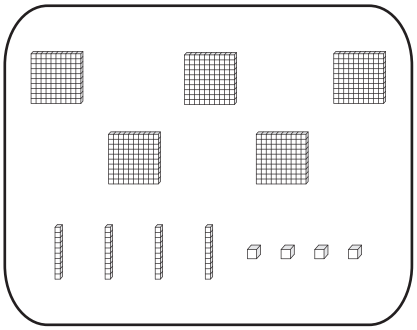

_____ – _____ = _____