Decimals on a Number Line

A) Write the missing decimals and complete each number line.

1) 3.18 3.19 3.2 3.21 ☐

2) 8.01 8.21 ☐ 8.61 8.81 9.01 9.21

3)

4) ☐

B)

1)

Preview

Become a member to unlock unrestricted access to both printable and online worksheets.

www.tutoringhour.com

A = _____ ; B = _____ ; C = _____

2) 0.18 1.18 2.18 M 4.18 L 6.18 7.18 N 9.18

L = _____ ; M = _____ ; N = _____