Comparing Decimals

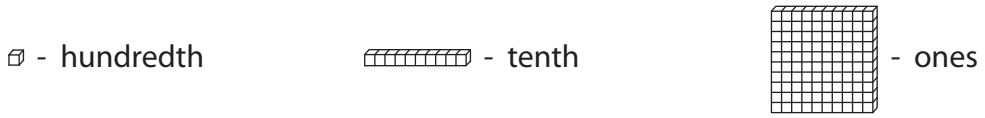

Compare each pair of decimals using the base-10 blocks.

1)

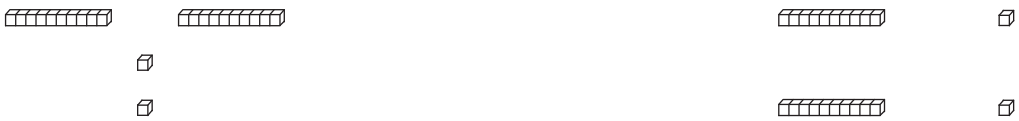

2)

3)

4)

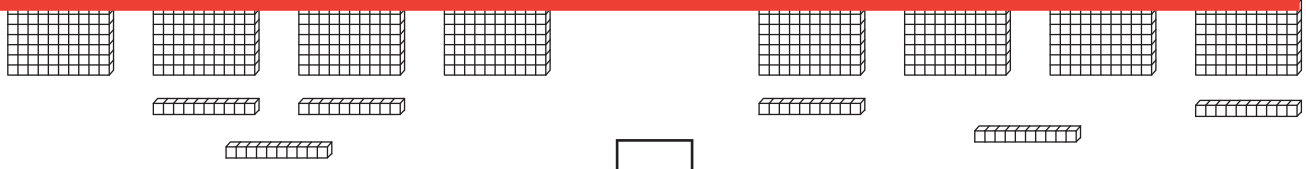

5)

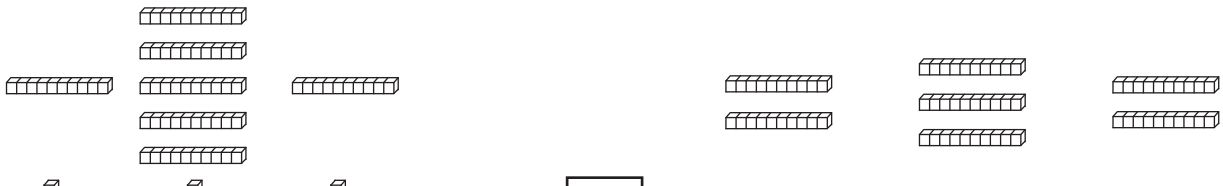

Preview

Become a member to unlock unrestricted access to both printable and online worksheets.

www.tutoringhour.com