Adding Decimals Using Blocks | Hundredths

Tens	Ones	Tenths	Hundredths
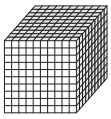	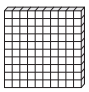	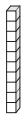	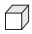

1) 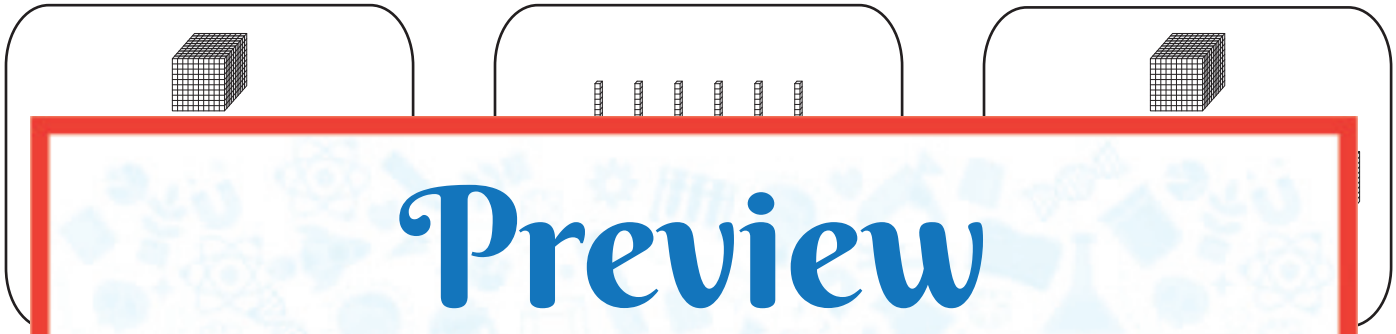

2) 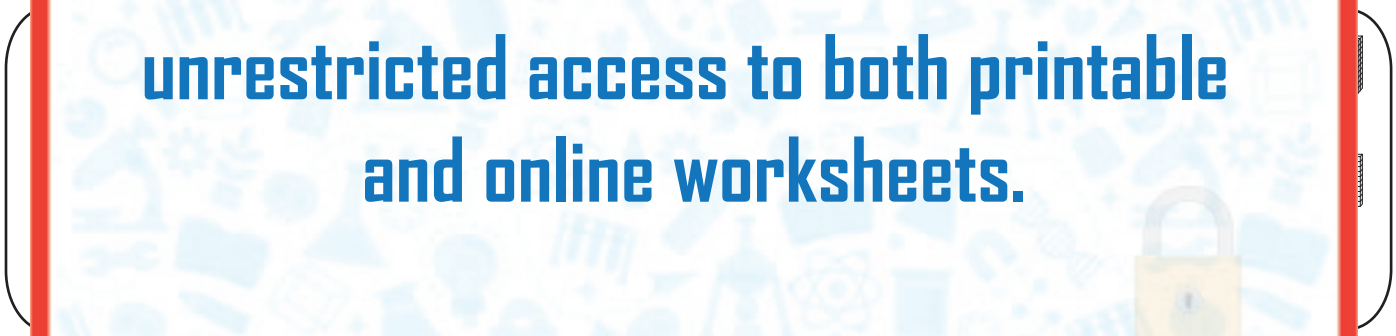

Preview

Become a member to unlock unrestricted access to both printable and online worksheets.

www.tutoringhour.com

_____ + _____ = _____

3) 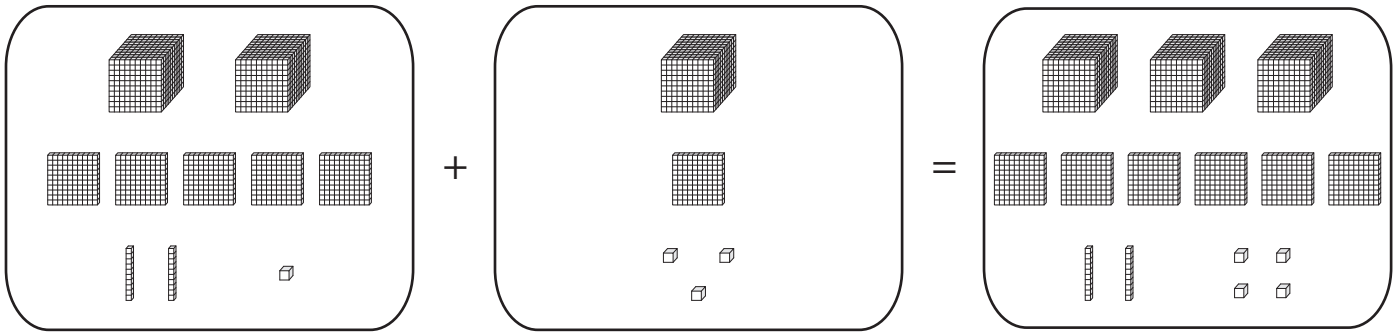

_____ + _____ = _____