Ten Frames | Counting to 20

How many counters are there?

1)

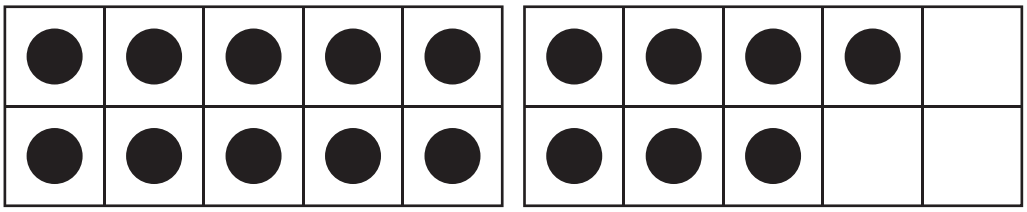

2)

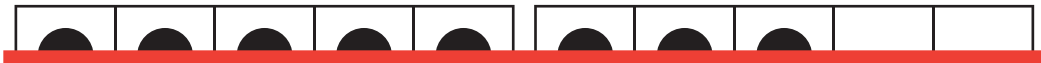

Preview

Become a member to unlock unrestricted access to both printable and online worksheets.

www.tutoringhour.com

3)

4)

5)

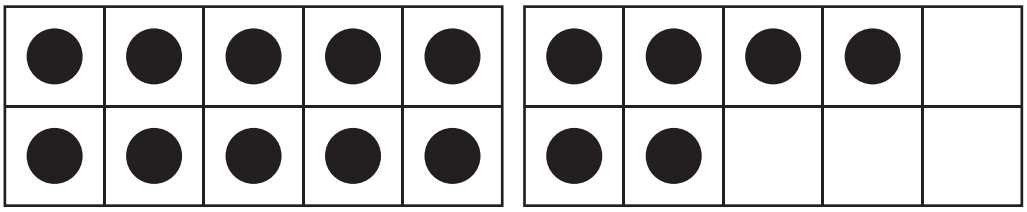

6)

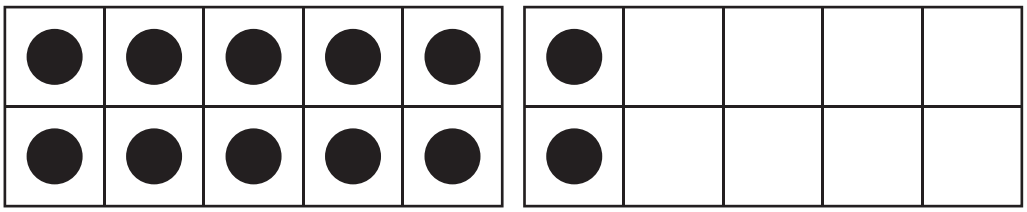