Addition Using Ten Frames

Find the sum.

1)

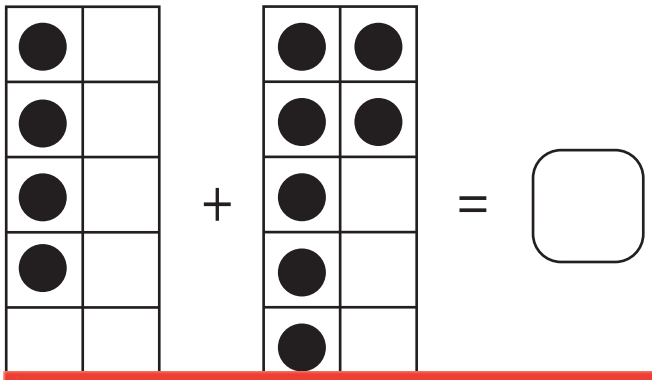

2)

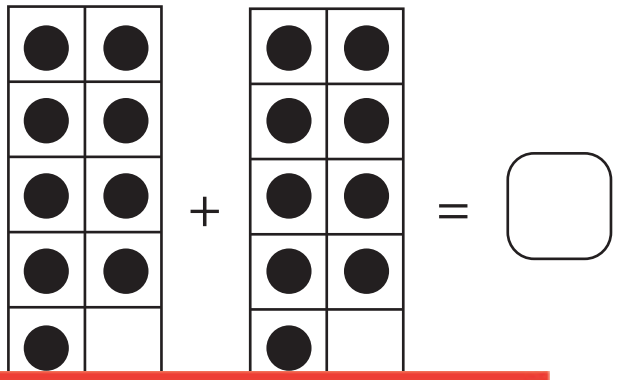

3)

5)

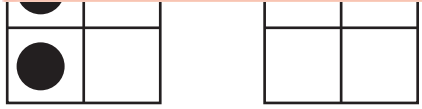

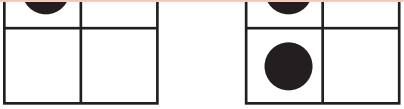

7)

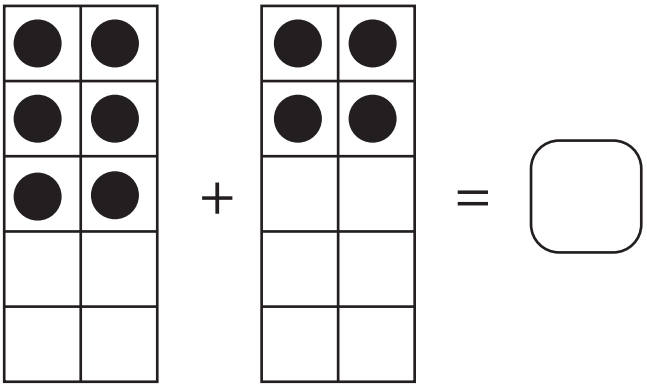

8)

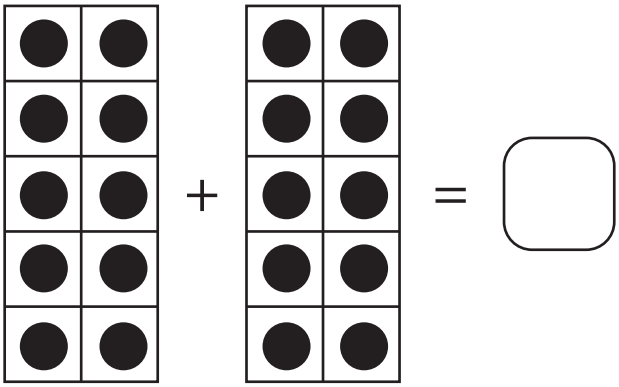

Preview

Become a member to unlock unrestricted access to both printable and online worksheets.

www.tutoringhour.com