More vs. Fewer

1) Natalie and Scarlet stacked their cones with ice-cream scoops. Whose cone had fewer scoops?

- ☐ Scarlet's
- ☐ Natalie's

Natalie's Cone	Scarlet's Cone
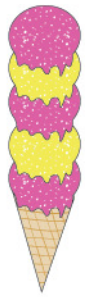	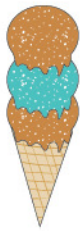

2) C
c
o

3) T
P
p

- ☐ Parking A

Preview

Become a member to unlock unrestricted access to both printable and online worksheets.

www.tutoringhour.com

4) Mom gave Susan and Shaun a bunch of balloons each. Whose bunch has more balloons?

- ☐ Susan's
- ☐ Shaun's

Susan's Balloons	Shaun's Balloons
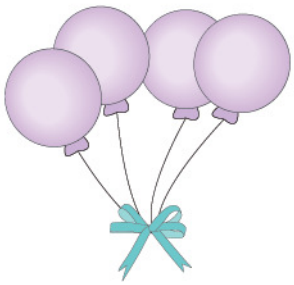	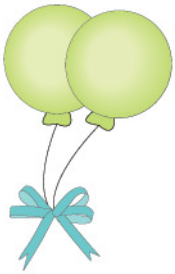