Counting to 20

Count and write the number of pictures in each set and compare them using >, <, or =.

1)

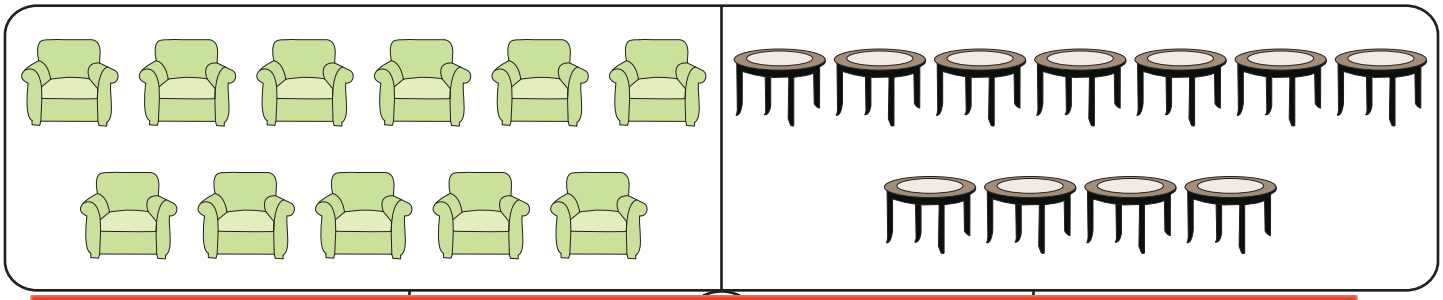

2)

3)

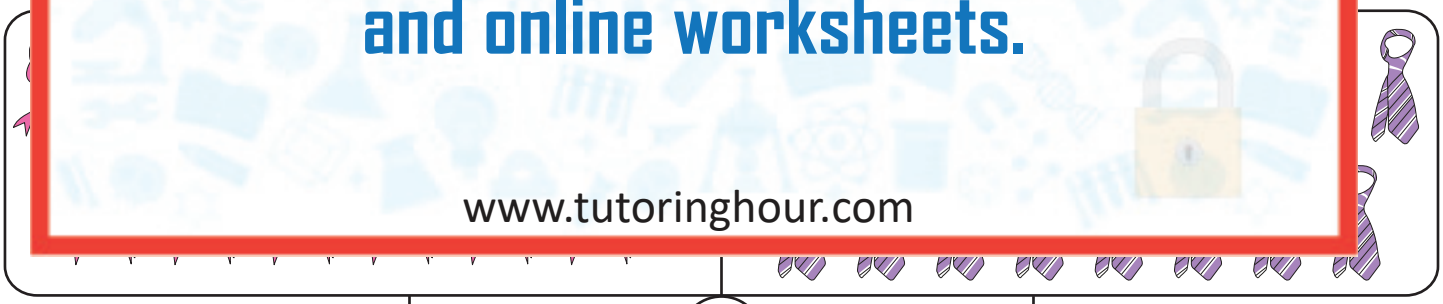

4)

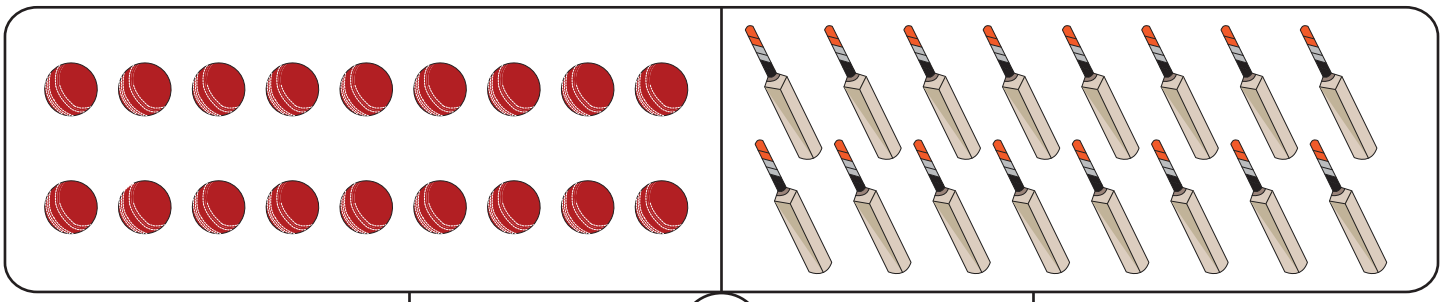

Preview

Become a member to unlock unrestricted access to both printable and online worksheets.

www.tutoringhour.com