Counting to 20

Count the number of objects in each set and circle the correct number.

1)

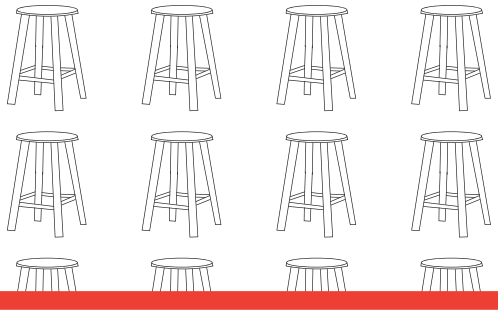

2)

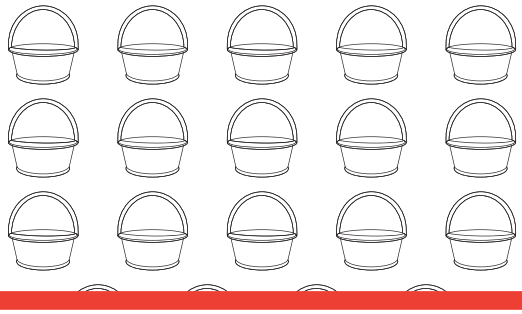

3)

Preview

Become a member to unlock unrestricted access to both printable and online worksheets.

www.tutoringhour.com

5)

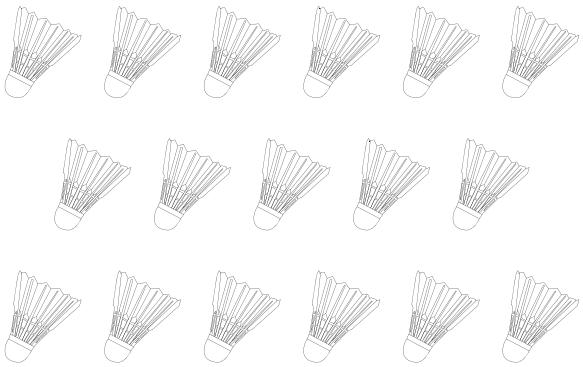

15 16 17 18

6)

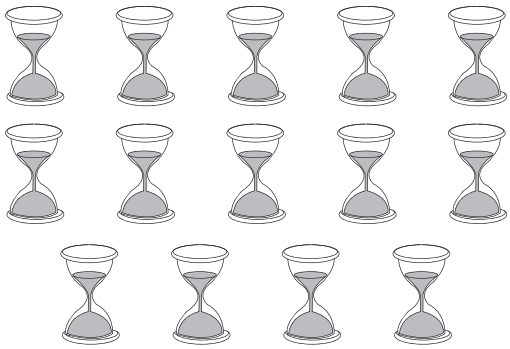

11 12 13 14