Counting Forward by Ones | Up to 10

Count forward by ones and fill in the missing numbers.

1)

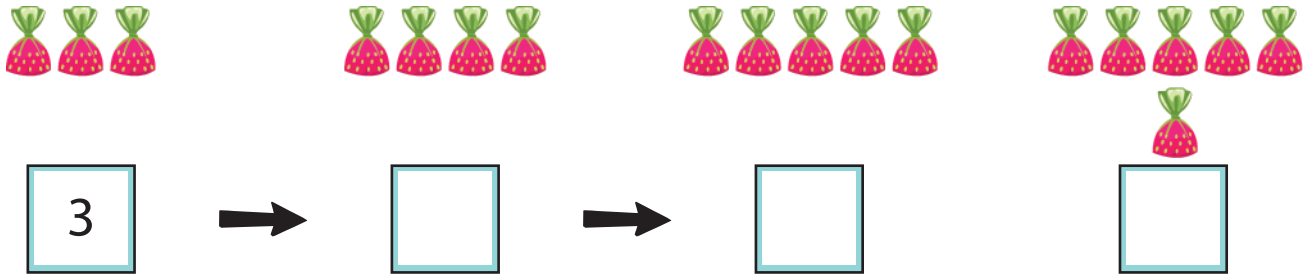

2)

3)

4)

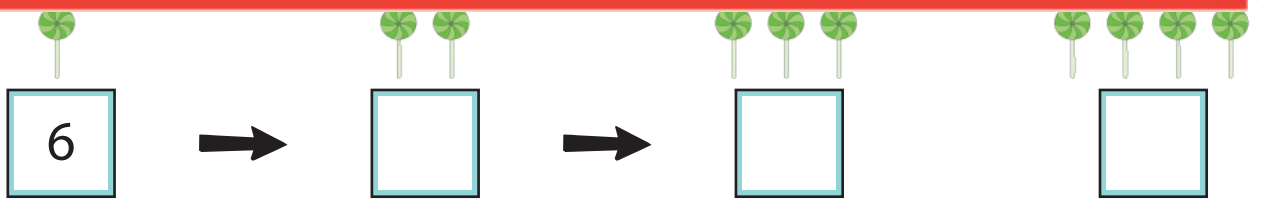

5)

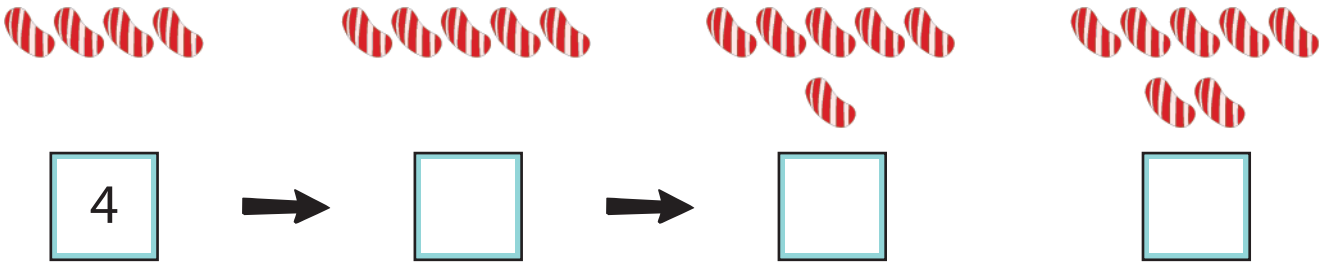

Preview

Become a member to unlock unrestricted access to both printable and online worksheets.

www.tutoringhour.com