Counting Backward by 2s

Count backward by 2s and write the missing numbers.

1) 8 ____ 4 ____

2) 16 14 ____ ____

3) 20 ____ ____ 14

4) 12 ____ 8 ____