Counting Backward by 10s

Count backward by 10s and write the missing numbers.

1) 40 ____ 20 ____

2) 80 70 ____ ____

3) 60 ____ 40 ____

4) 100 ____ ____ 70