Comparing Liquid Volumes

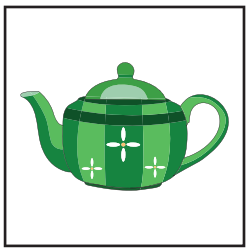

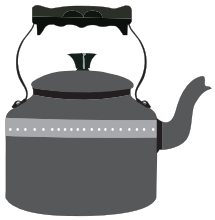

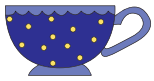

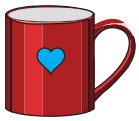

A) Circle the containers with a lesser capacity than the given container.

B) Circle the containers with a greater capacity than the given container.

C) C

1) T

2) T

D) C

1) F

Preview

Become a member to unlock unrestricted access to both printable and online worksheets.

www.tutoringhour.com

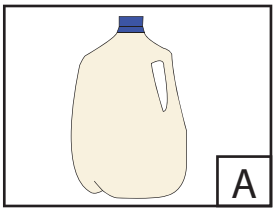

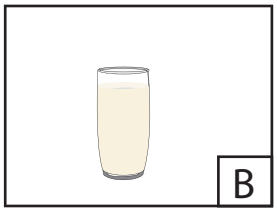

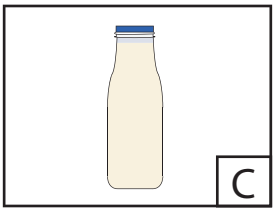

B → _____ → _____

2)

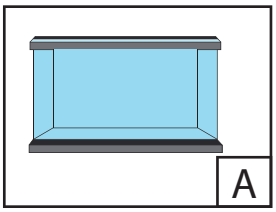

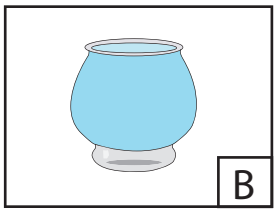

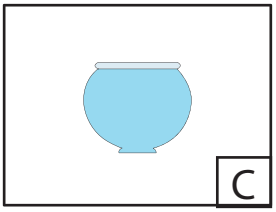

From the one that holds the most to the one that holds the least

A → _____ → _____