Reading Graduated Cylinders

Write the reading shown on each graduated cylinder.

1)

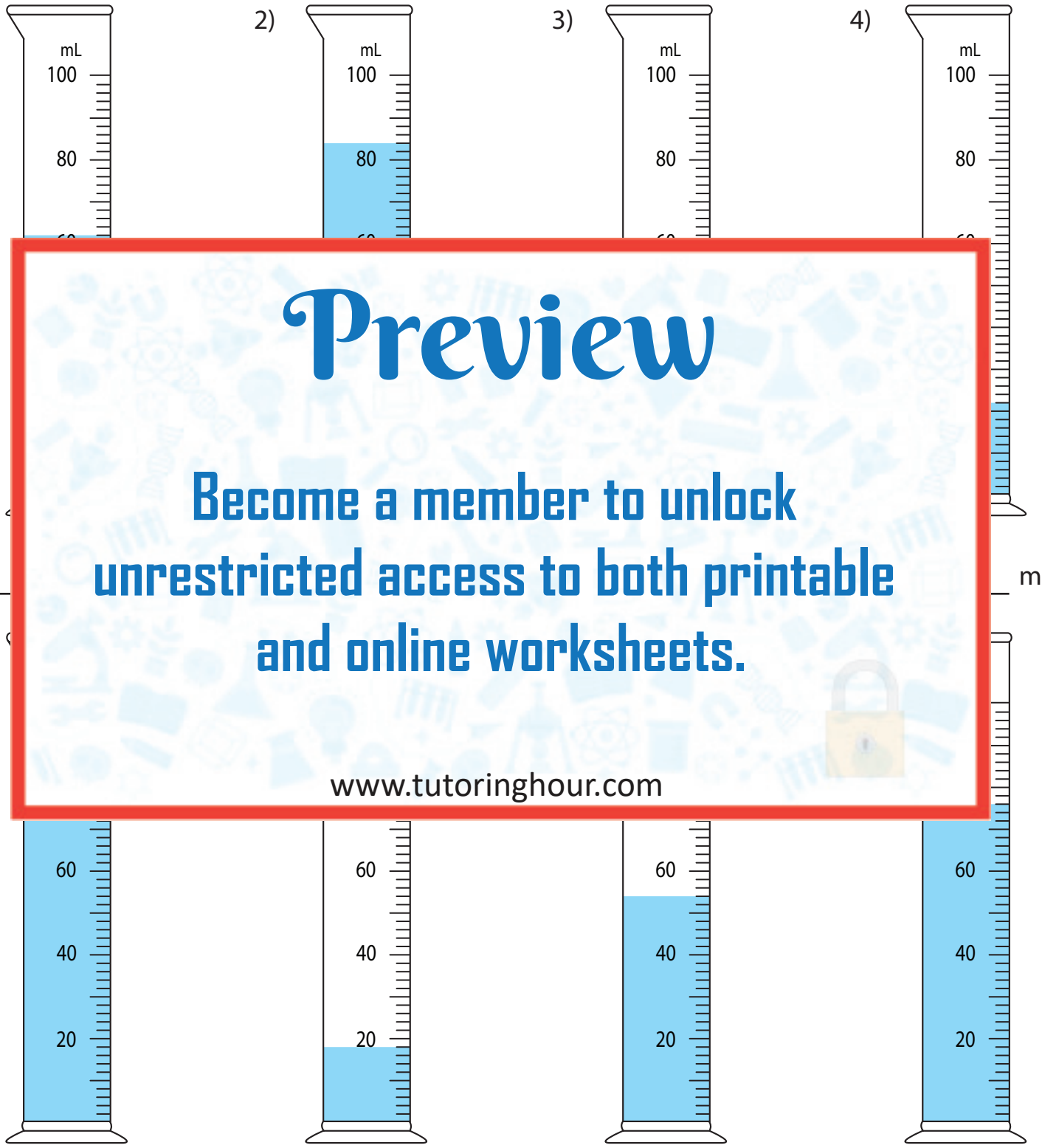

2) 3) 4)

5)

_____ mL _____ mL _____ mL _____ mL

Preview

Become a member to unlock unrestricted access to both printable and online worksheets.

www.tutoringhour.com