Capacity

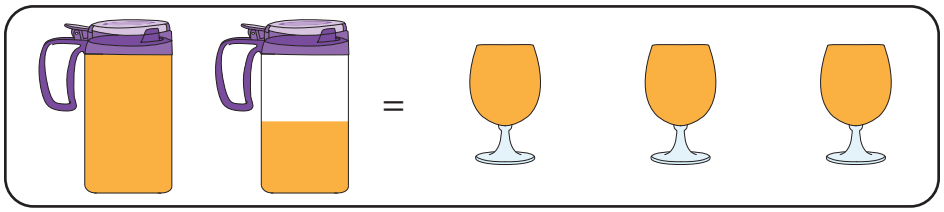

A) Observe the comparisons and select the appropriate option based on the key provided.

1) 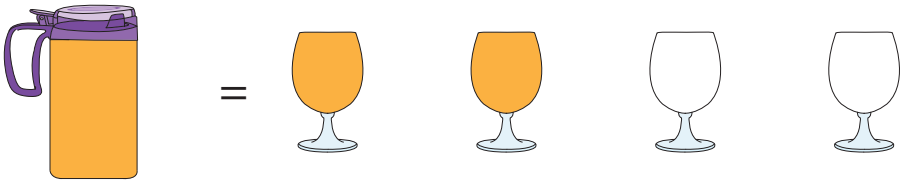 ☐ Yes ☐ No

2) 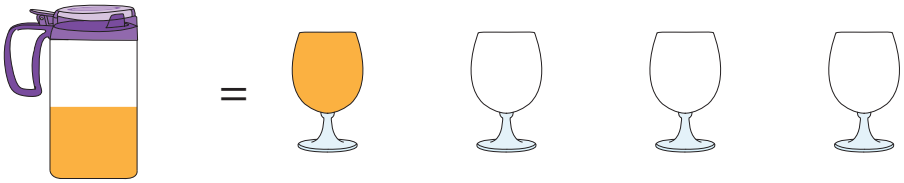 ☐ Yes ☐ No

3) 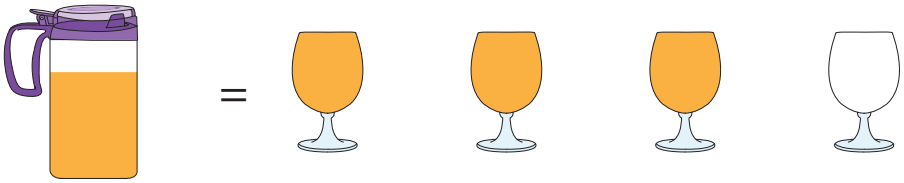 ☐ Yes ☐ No

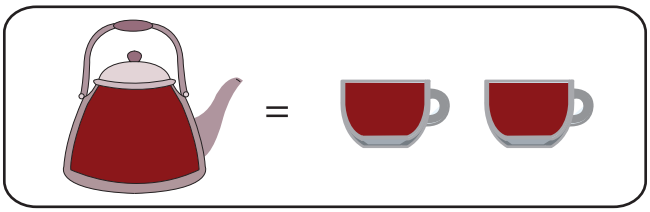

B) Based on the provided key and the tea level in each kettle, determine how many cups can be filled and color the cups accordingly.

1) 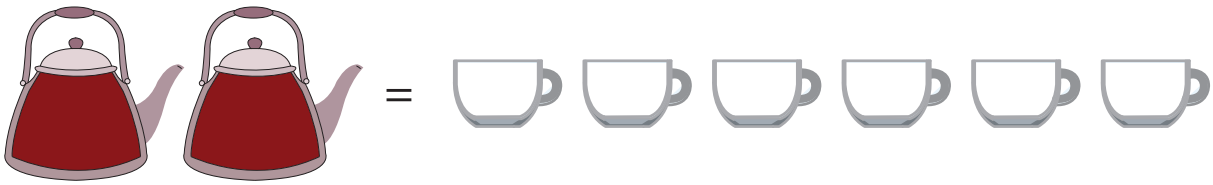

2) 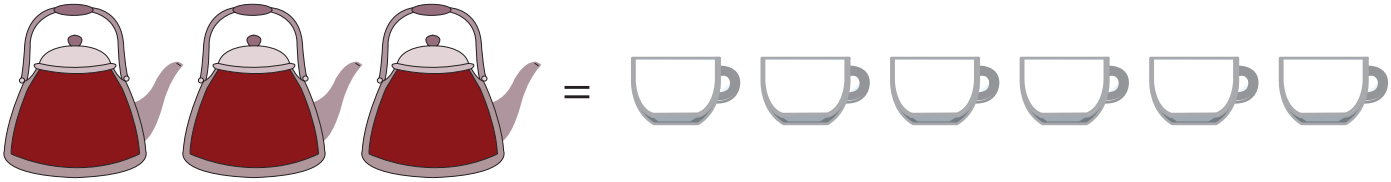