# Base Ten Blocks

Count the base ten blocks. Write the number of thousands that can be formed and the left over hundreds.

1)

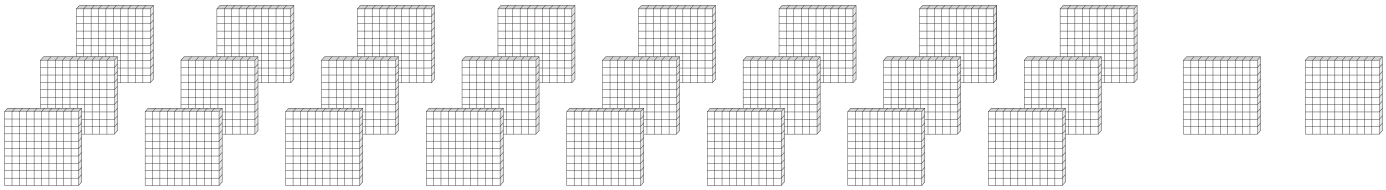

_____ thousands _____ hundreds

2)

3)

4)

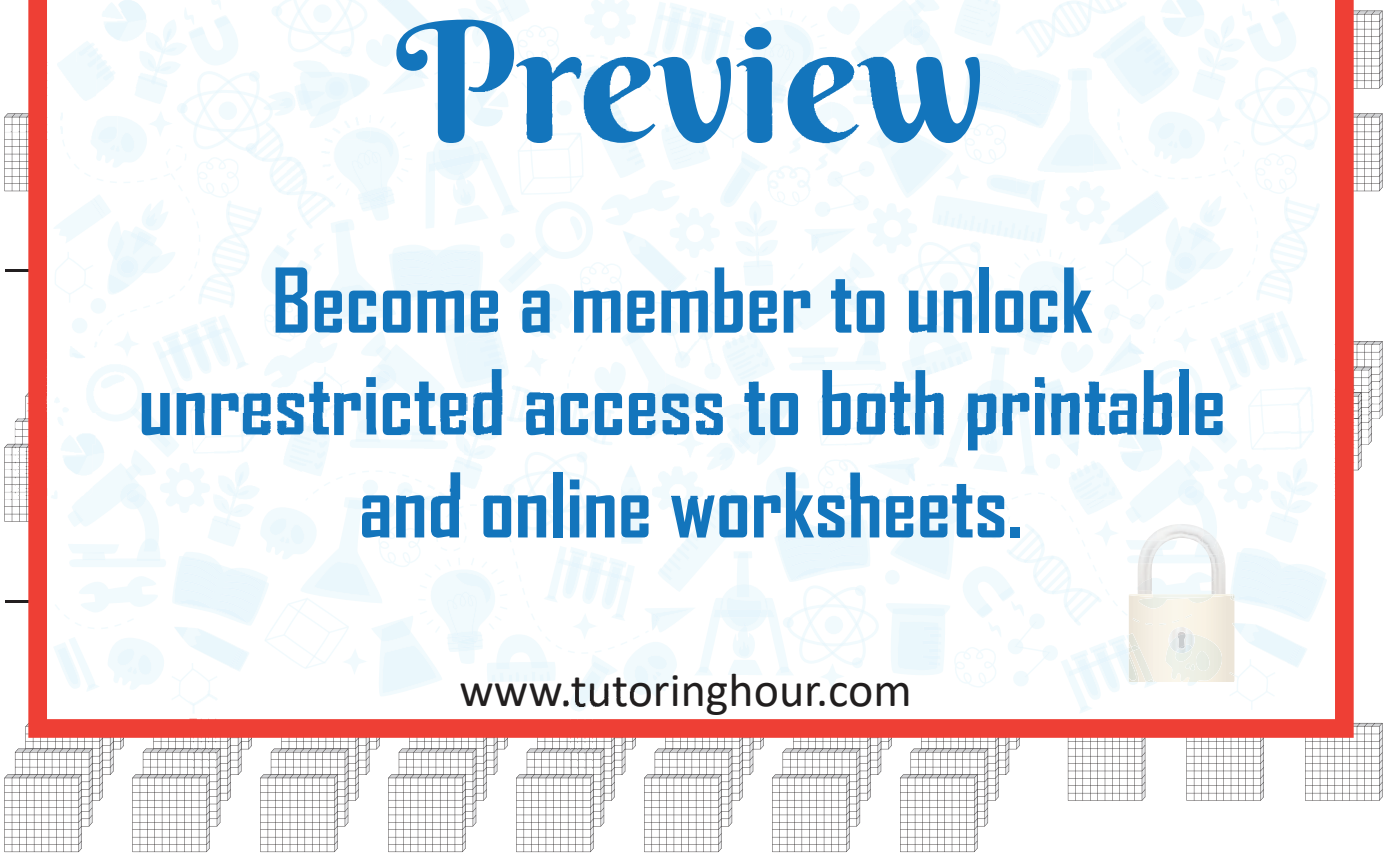

_____ thousands _____ hundreds

5)

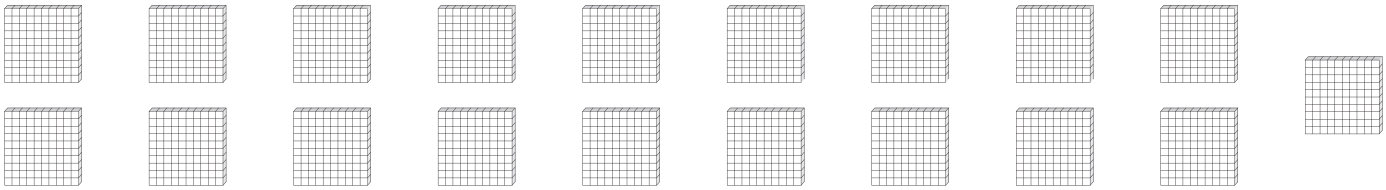

_____ thousands _____ hundreds

Preview

Become a member to unlock unrestricted access to both printable and online worksheets.

www.tutoringhour.com