Base Ten Blocks

Write the number formed by each set of base ten blocks.

1)

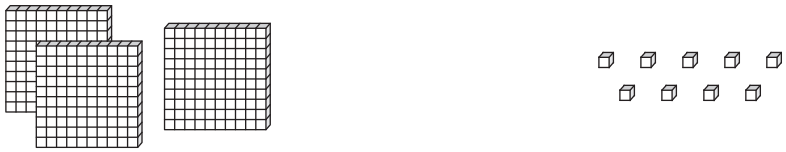

_____

2)

3)

4)

5)

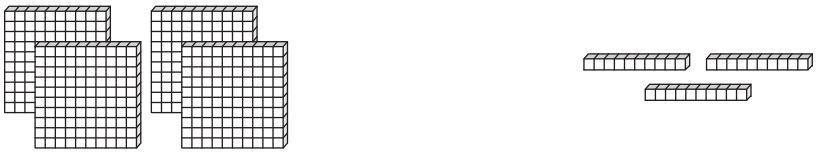

_____

6)

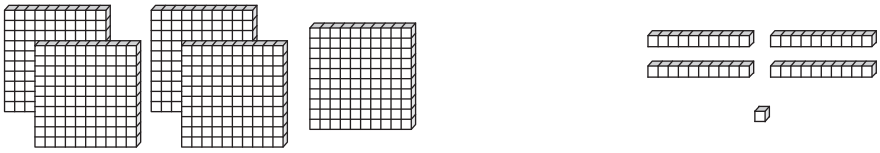

_____

Preview

Become a member to unlock unrestricted access to both printable and online worksheets.

www.tutoringhour.com