Reading and Interpreting Bar Graphs

1)

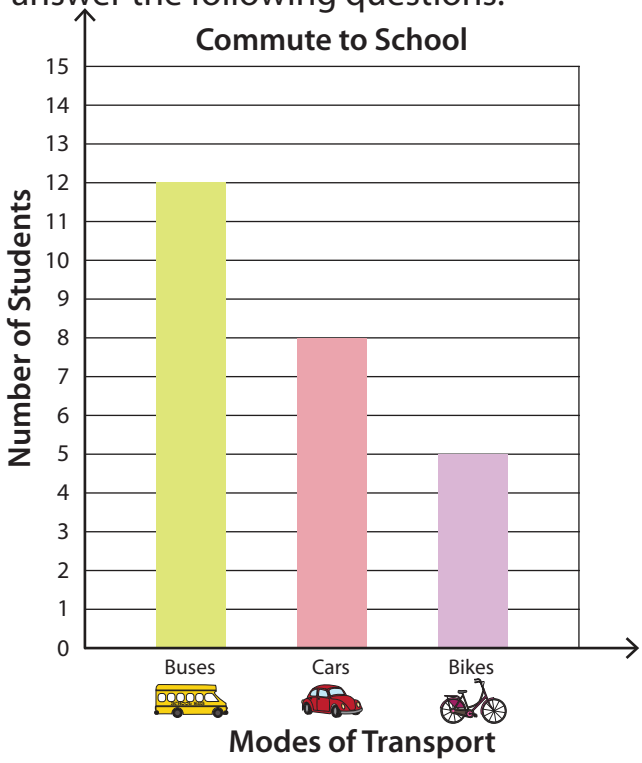

Mr. Fredrickson surveyed the students in his class to find out how they get to school every day, and recorded their response in the form of a bar graph. Read the data and answer the following questions.

Modes of Transport	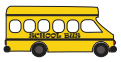	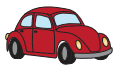	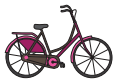
Number of Students			

2) The bar graph illustrates how many smartphones and tablets were sold at a store in a day. Read the graph and answer the questions.

1) How many 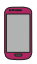 were sold?

_____

2) How many 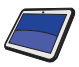 were sold?

_____

3) How many more 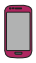 than 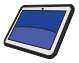 were sold?

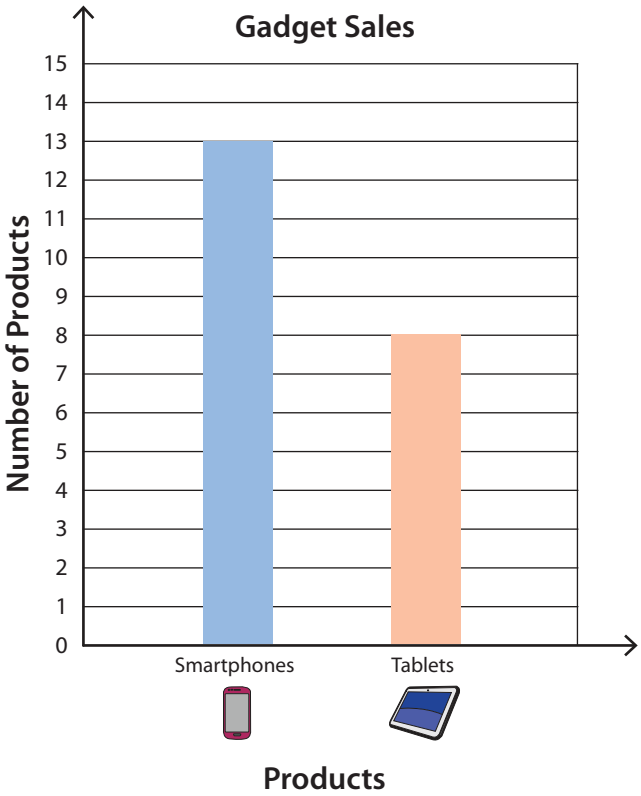

_____