Area of a Square

Answer Key

Find the area of each square.

1)

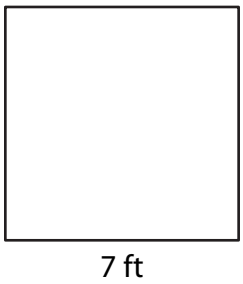

Area = **49 ft²**

2)

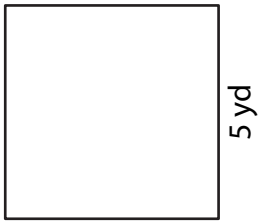

Area = **25 yd²**

3)

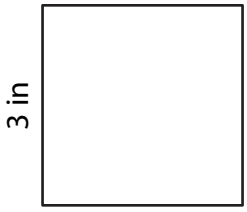

Area = **9 in²**

4)

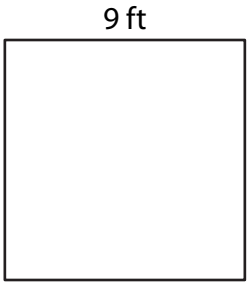

Area = **81 ft²**

5)

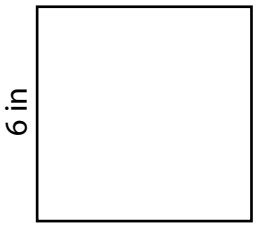

Mark designs a logo in the shape of a square with each side measuring 6 inches. What is the area of the logo?

36 square inches

6)

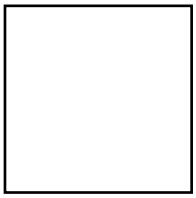

John is cutting a piece of fabric in the shape of a square. If each side measures 2 yards, what is the area of the fabric?

4 square yards