Area of Rectilinear Figures

Find the area of each figure.

1)

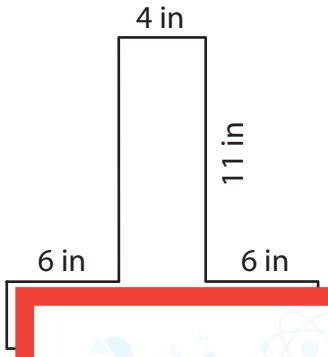

2)

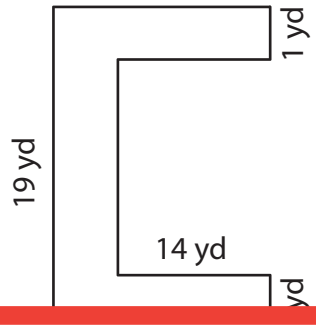

3)

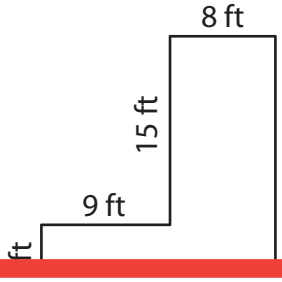

Preview

Become a member to unlock unrestricted access to both printable and online worksheets.

www.tutoringhour.com

4)

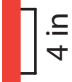

7)

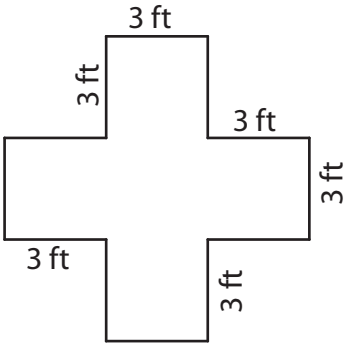

Area = _____

8)

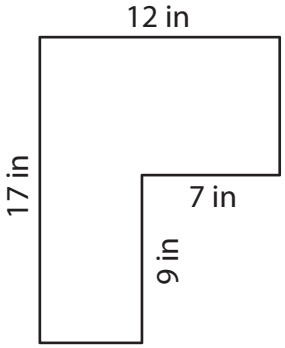

Area = _____

9)

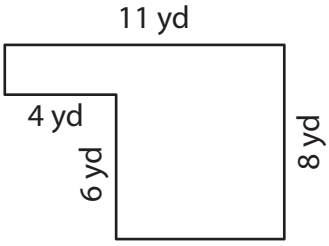

Area = _____