Area of Rectilinear Figures

Answer Key

Find the area of the shaded region in each grid.

= 1 yd²

1)

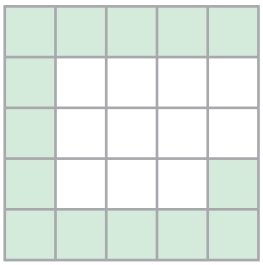

Area = 14 yd²

2)

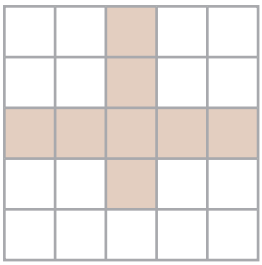

Area = 8 yd²

3)

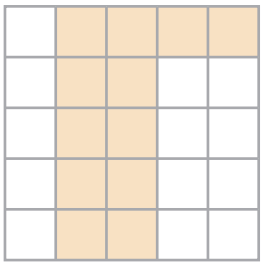

Area = 12 yd²

4)

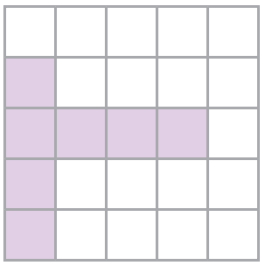

Area = 7 yd²

5)

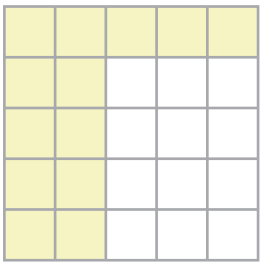

Area = 13 yd²

6)

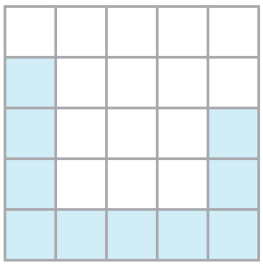

Area = 10 yd²

7)

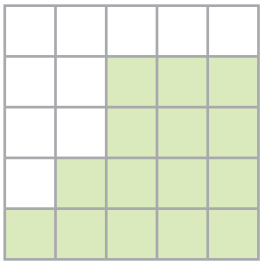

Area = 15 yd²

8)

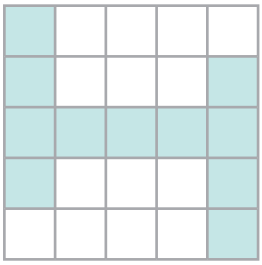

Area = 11 yd²

9)

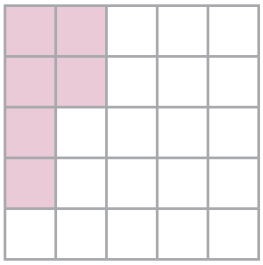

Area = 6 yd²

10)

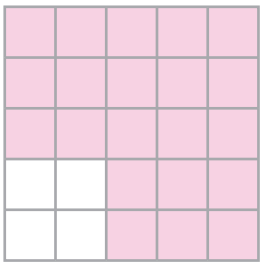

Area = 21 yd²

11)

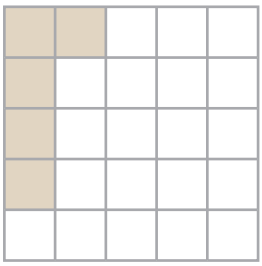

Area = 5 yd²

12)

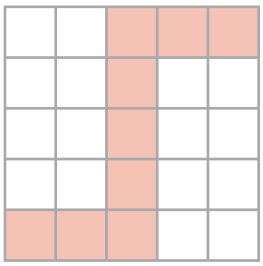

Area = 9 yd²