Finding the Length or Width

Find the length or width of each rectangle.

1)

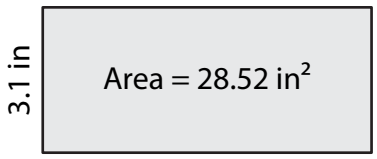

2)

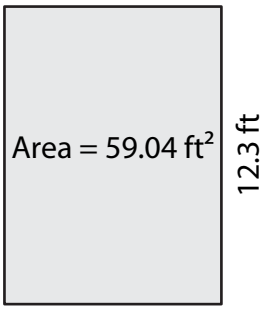

3)

Preview

Become a member to unlock unrestricted access to both printable and online worksheets.

www.tutoringhour.com

5)

6)

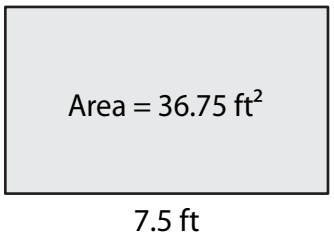

An artist's canvas is 7.5 feet long. If its area is 36.75 square feet, what is the width of the canvas?